20 Rakamının içindeki arabaları ok işareti yönünde gidecekleri yere götürelim?

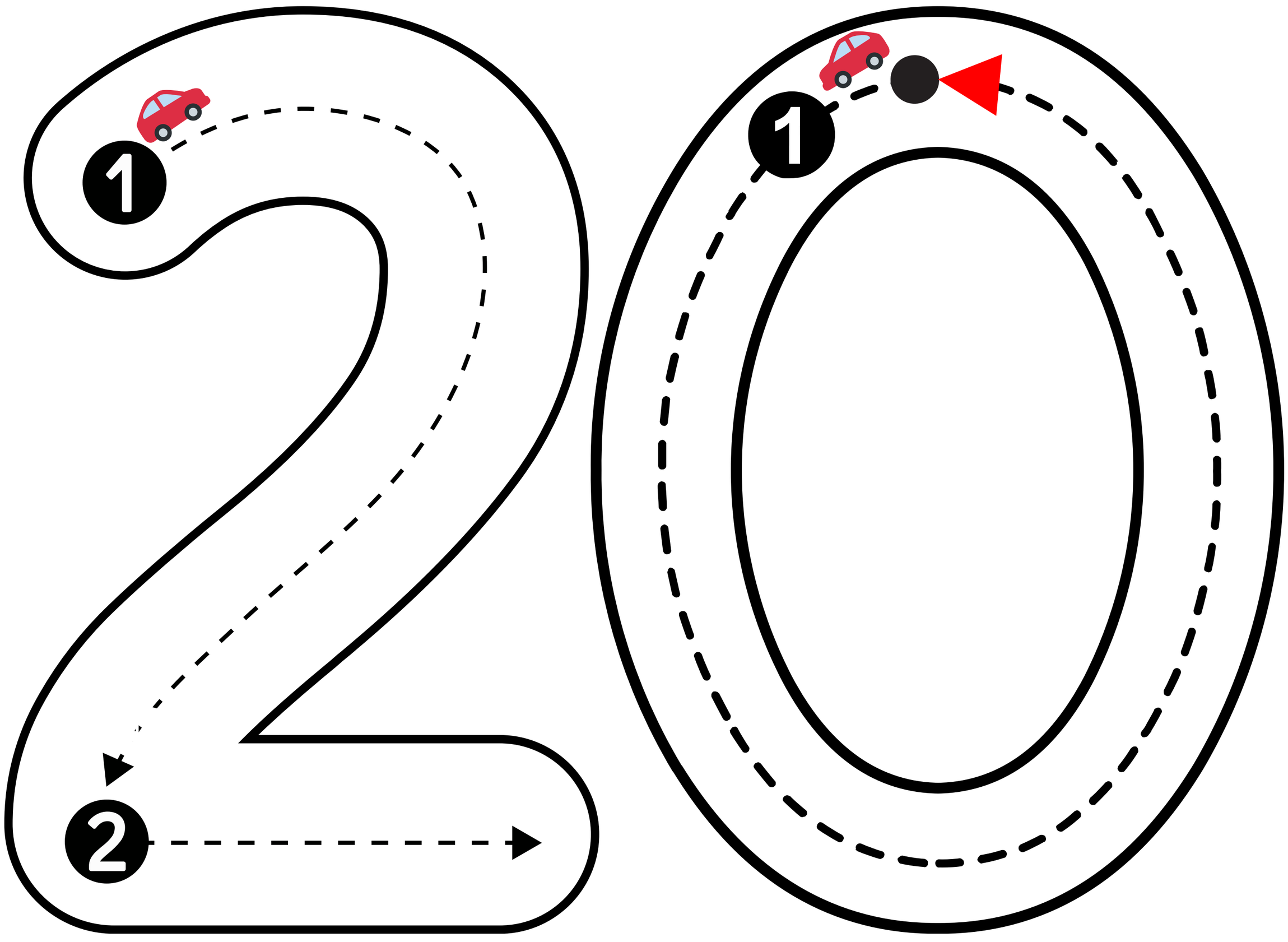

annenin okulu

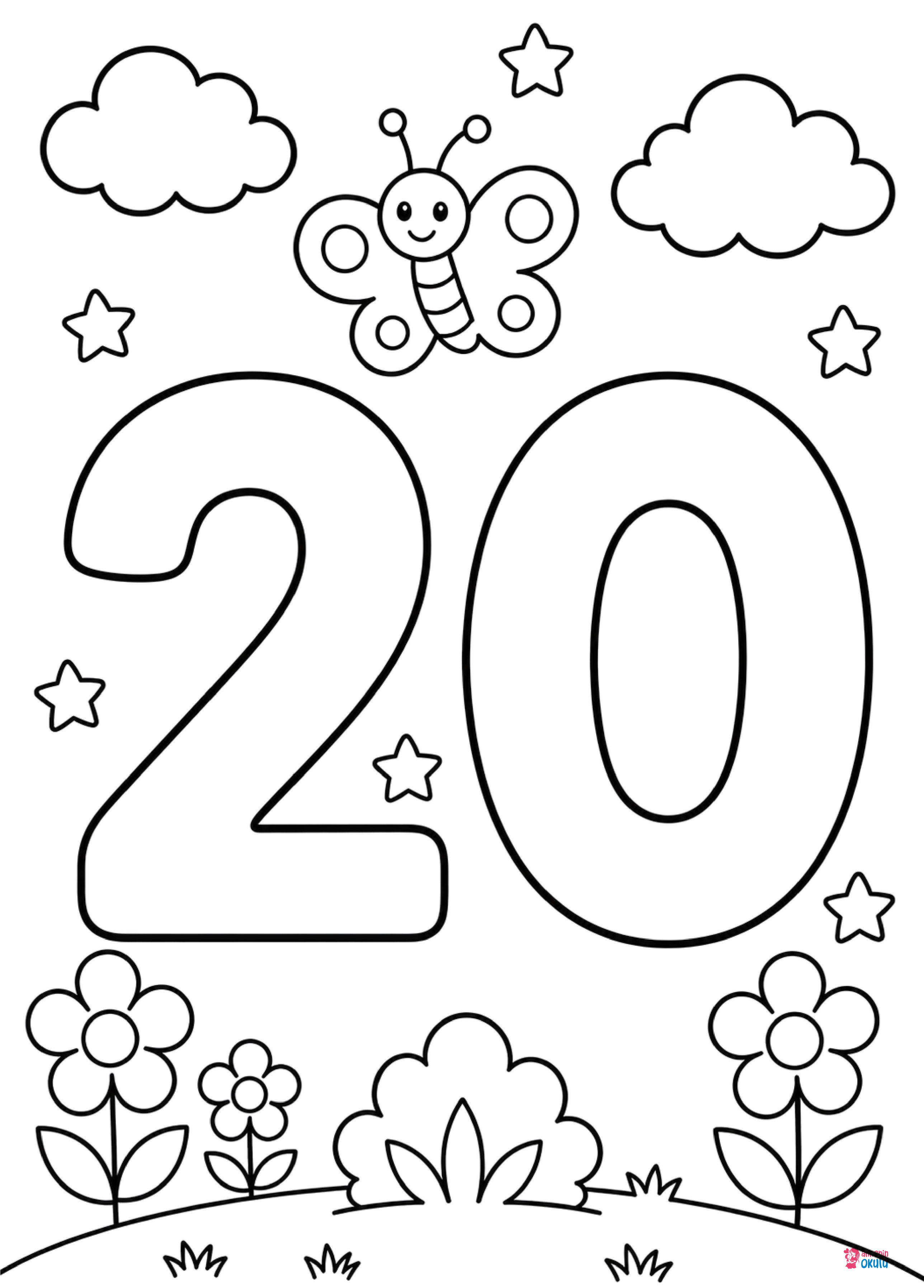
20

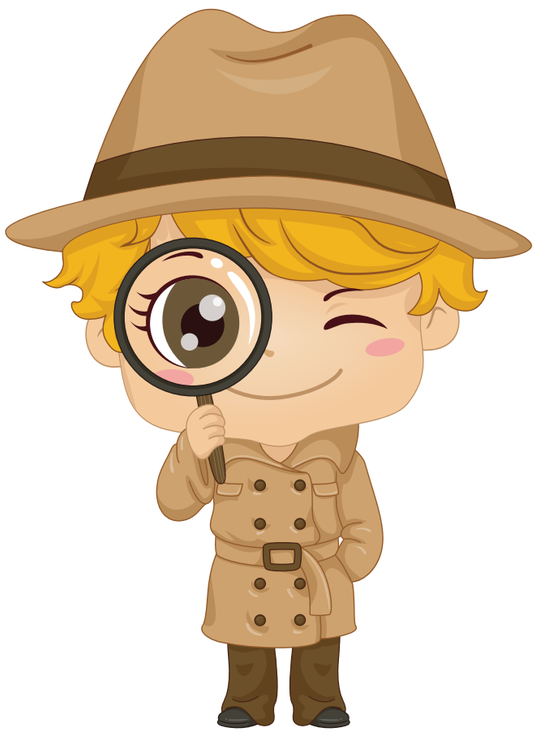

Aşağıdakilerden 20 yazan daireleri boyayalım.

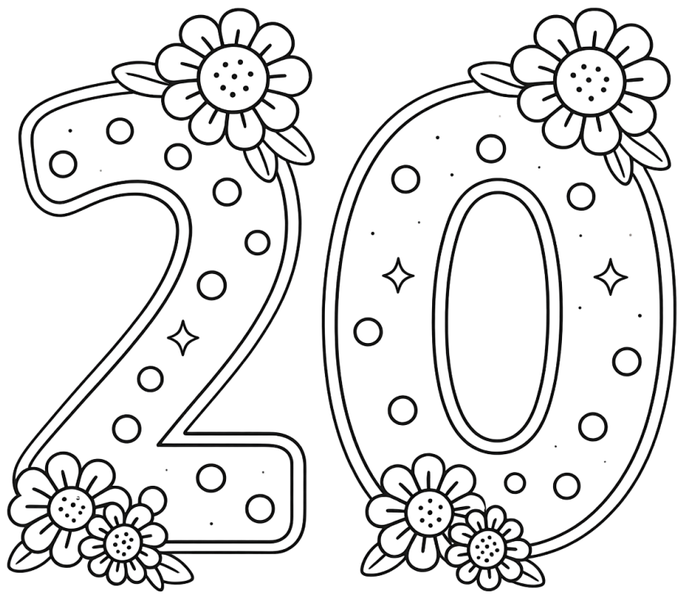

20 18 4 17 19

17 19 18 9 20

12 3 20 18 14

18 20 6 19 4

19 5 14 20 18

annenin okulu

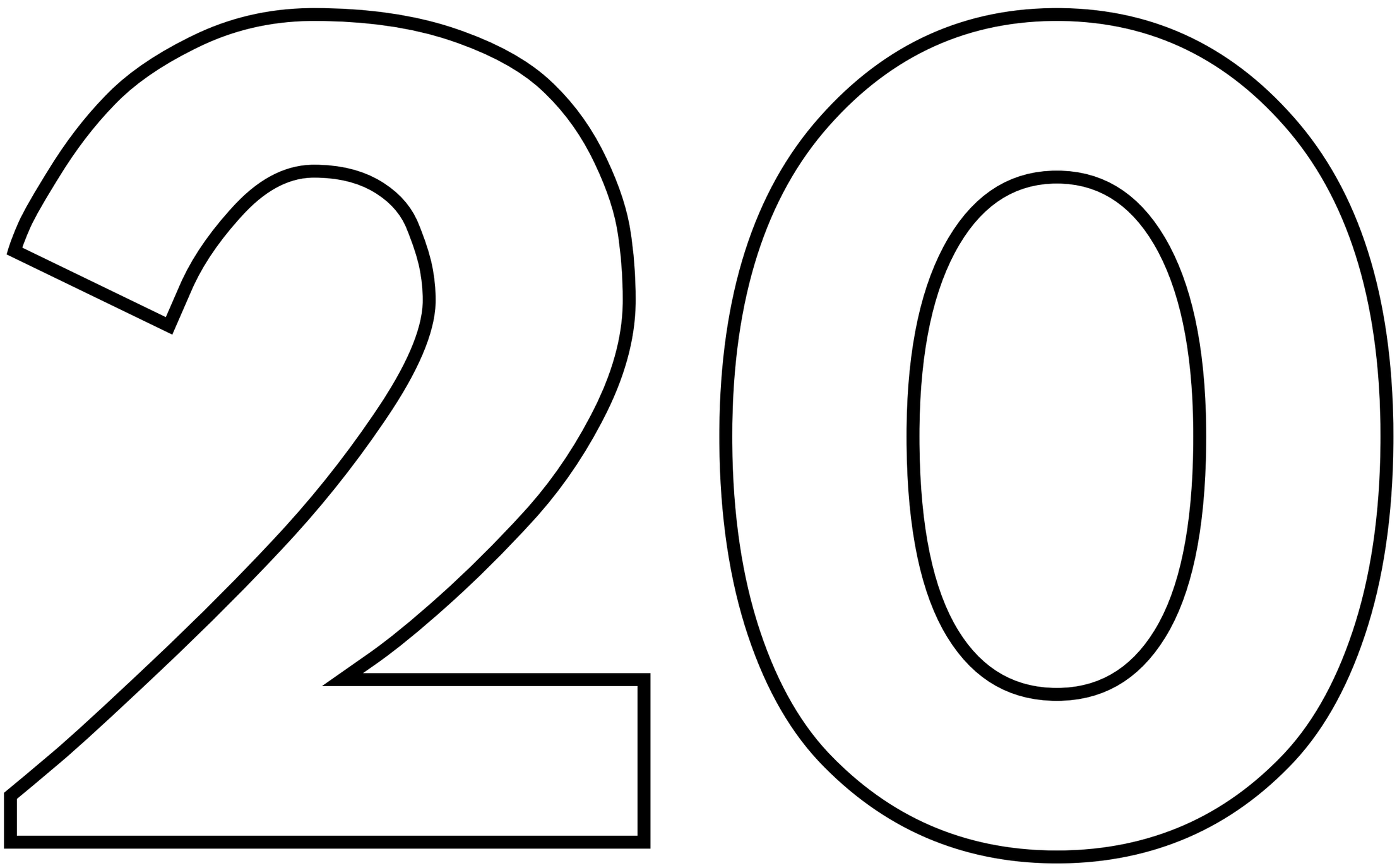

20 Rakamını kullanarak resim çizelim?

annenin okulu

Aşağıda kaç tane kalem var?
Kalemleri boyayıp 20 rakamlarının çizgilerinden giderek tamamlayalım.

20

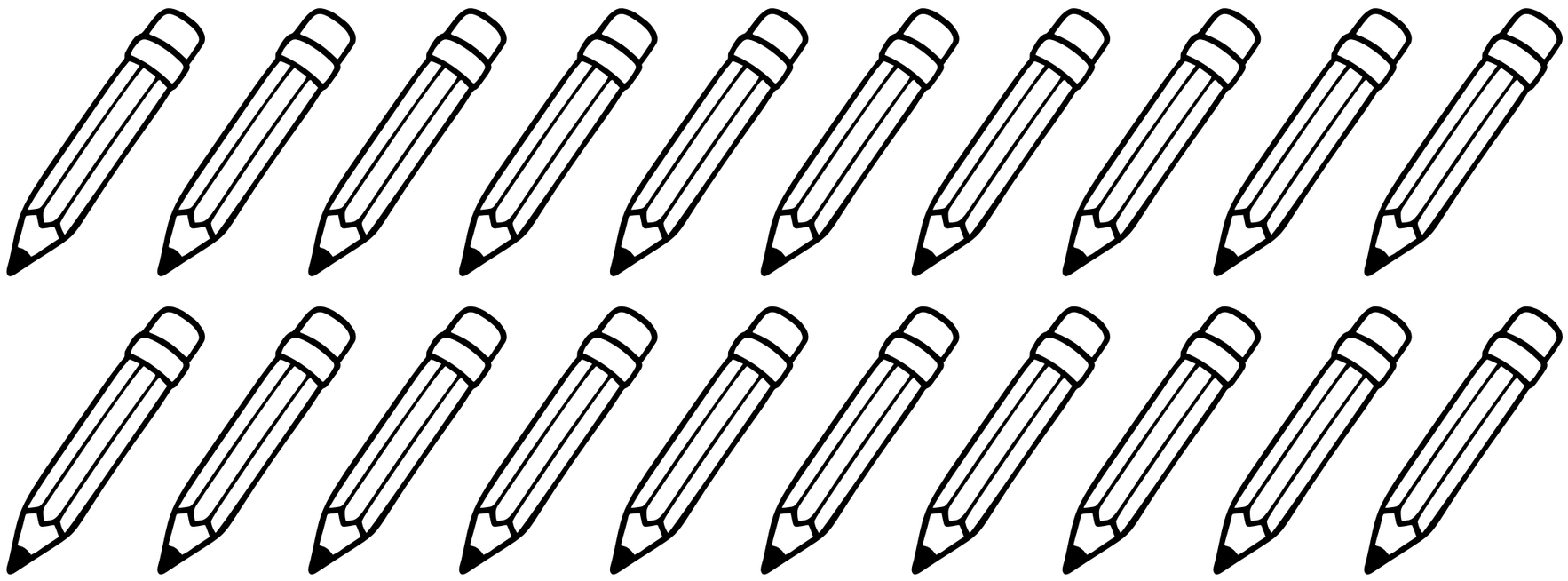

20 20 20 20 20

20 20 20 20 20

20 20 20 20 20

20 20 20 20 20

20 20 20 20 20

annenin okulu

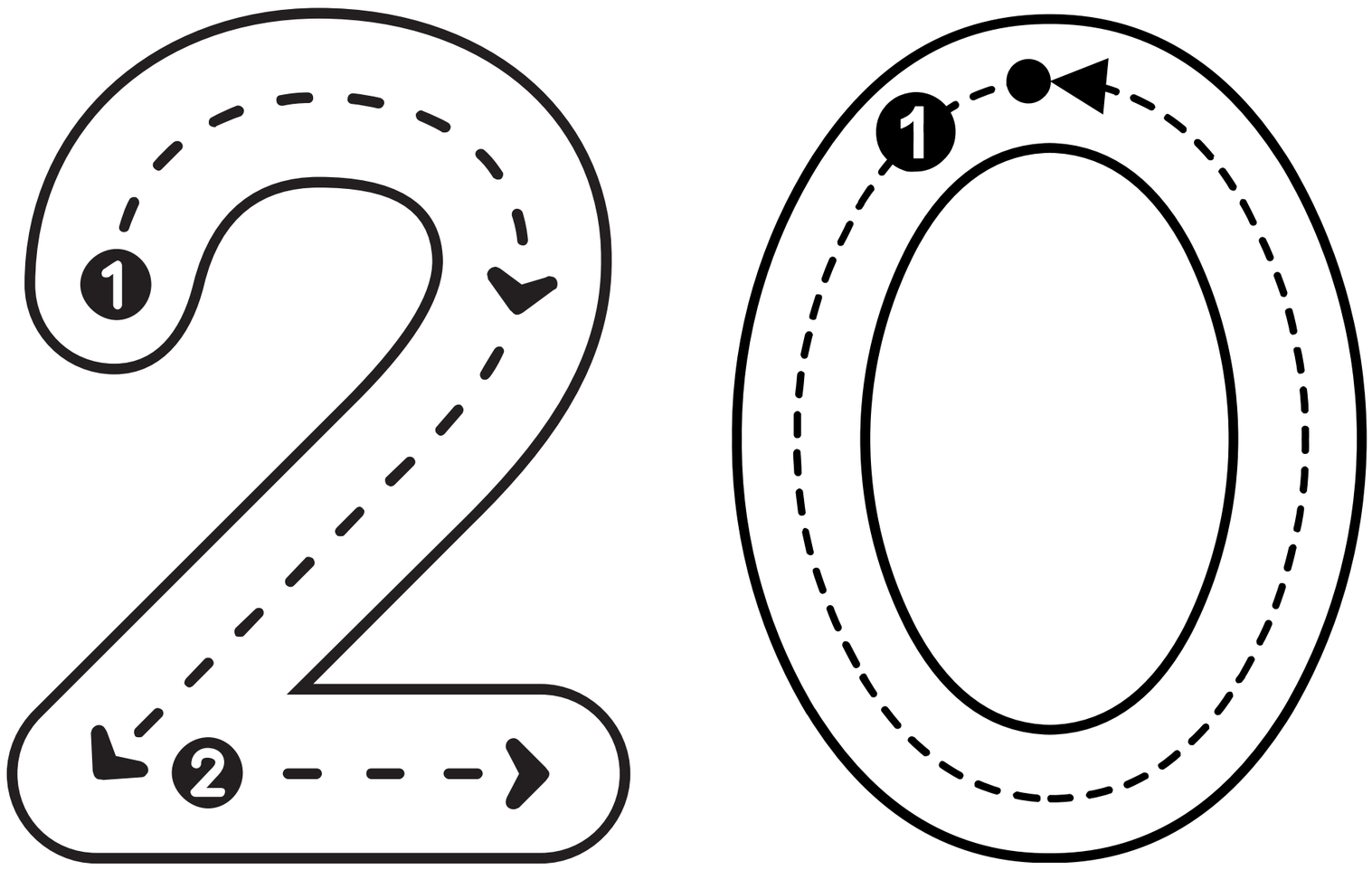

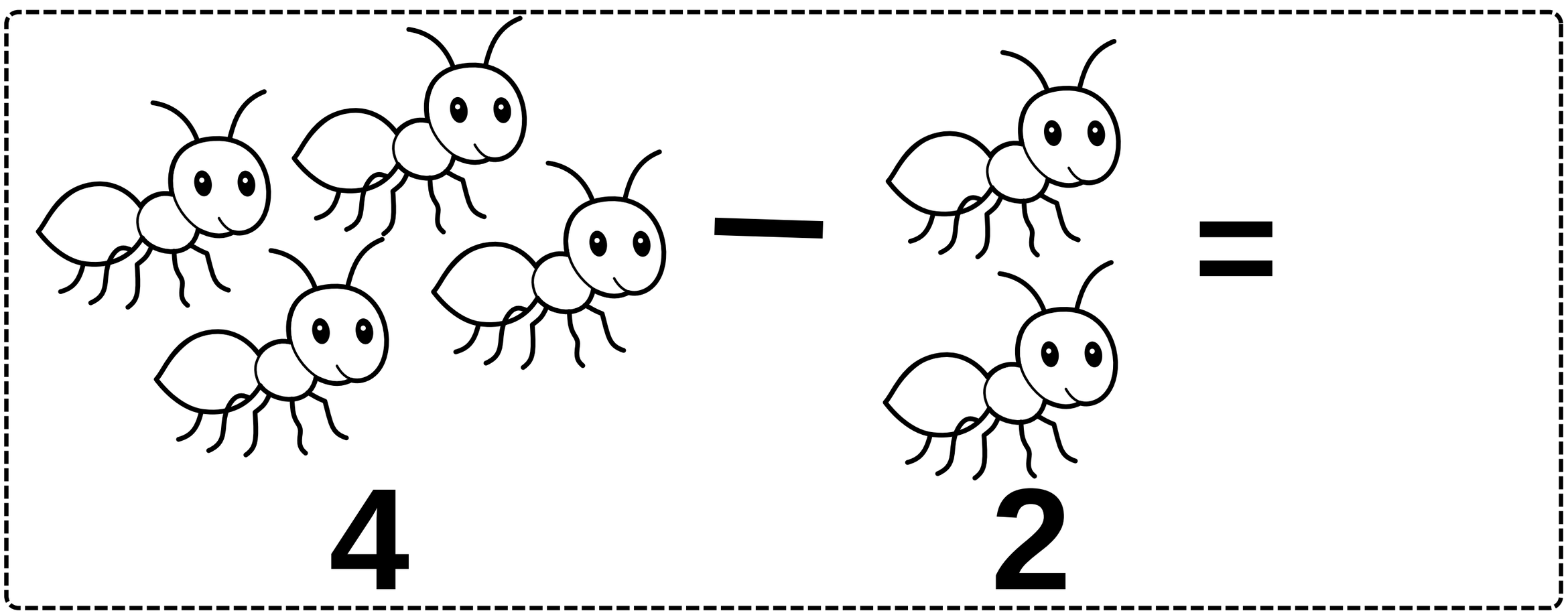

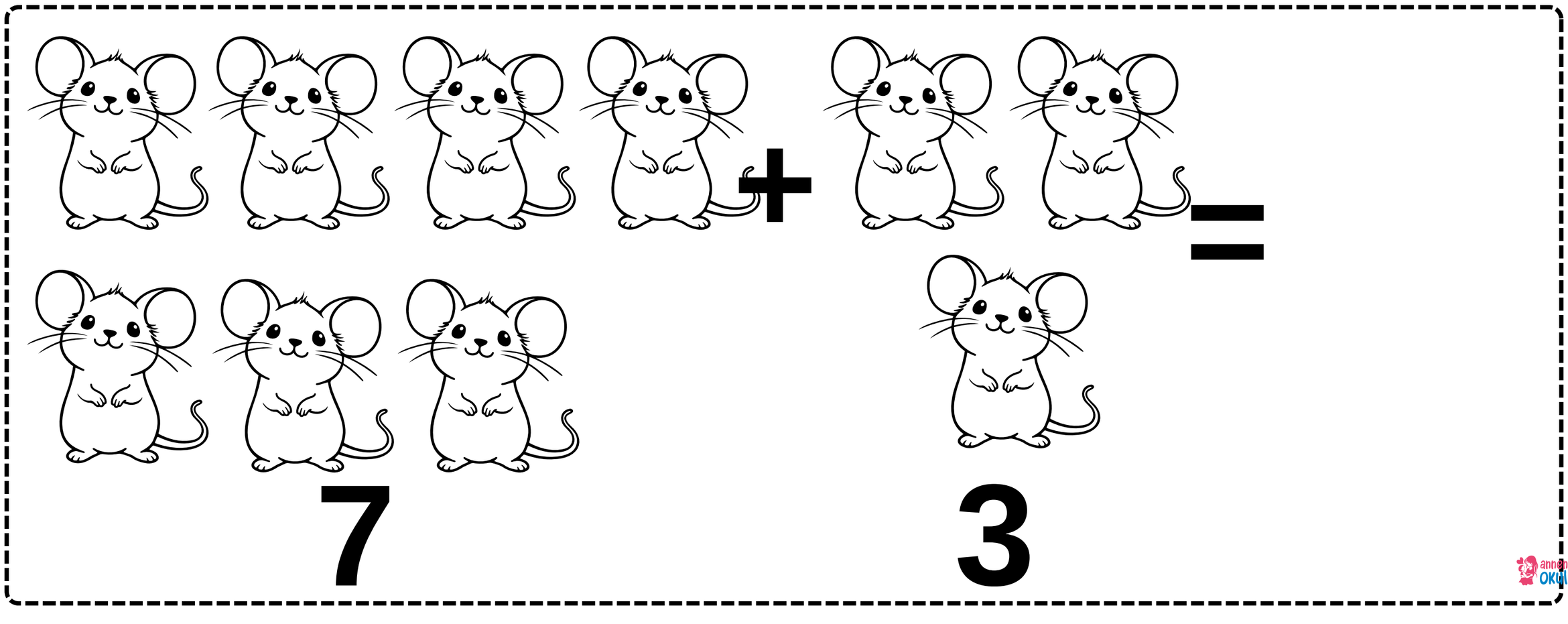

20 sayısının kesik çizgilerinin üzerinden kalem ile çizelim, toplama/çıkarma işlemlerini yapalım.