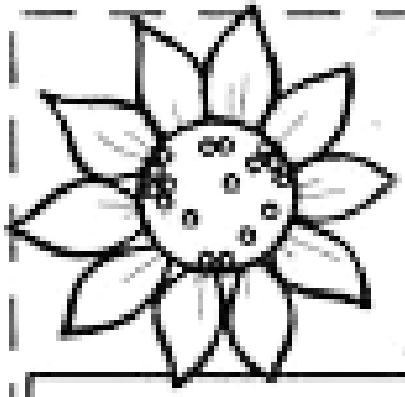

Aşağıdaki çiçeklerin çiçek yapraklarını sayarak doğru sayıdaki rakamı boyar mısın?

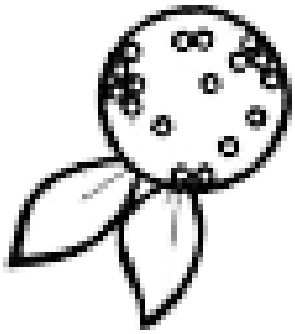

2 4 3

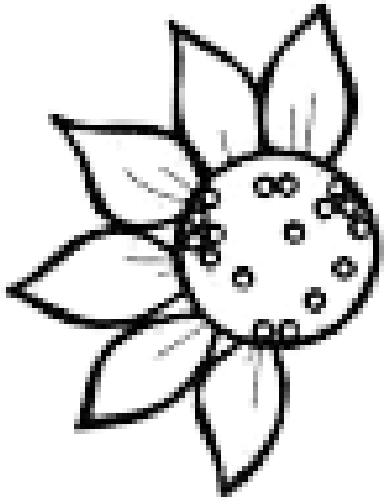

7 5 6

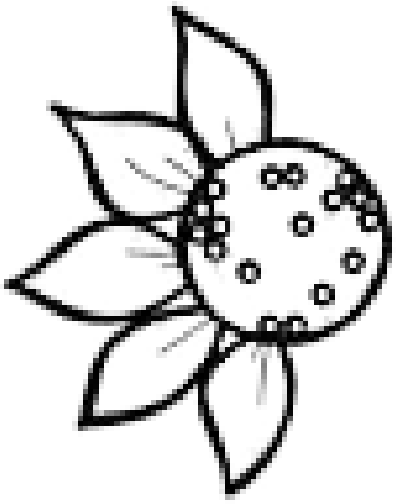

7 5 6

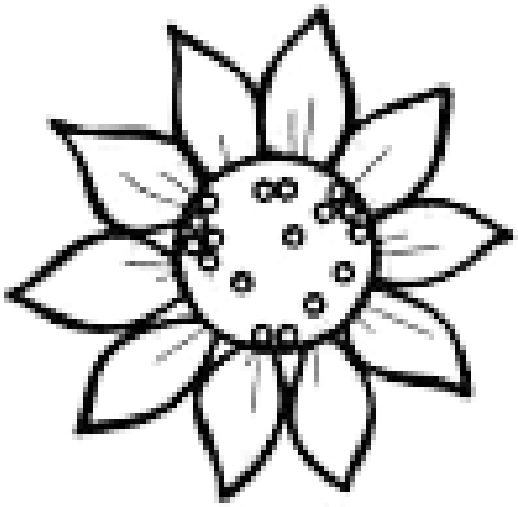

10 8 9

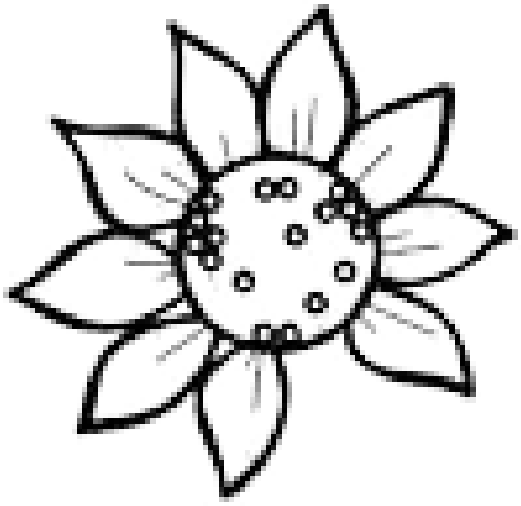

9 10 8

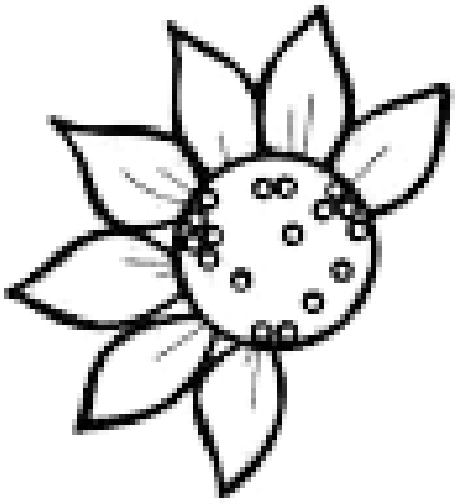

5 6 7

A Planning Playtime product © 2011 | By Amy Newcomb. All rights reserved

Aşağıdaki bitkinin gelişim aşamalarını keserek doğru yerlere yapıştırır mısın?

1	2	3	4

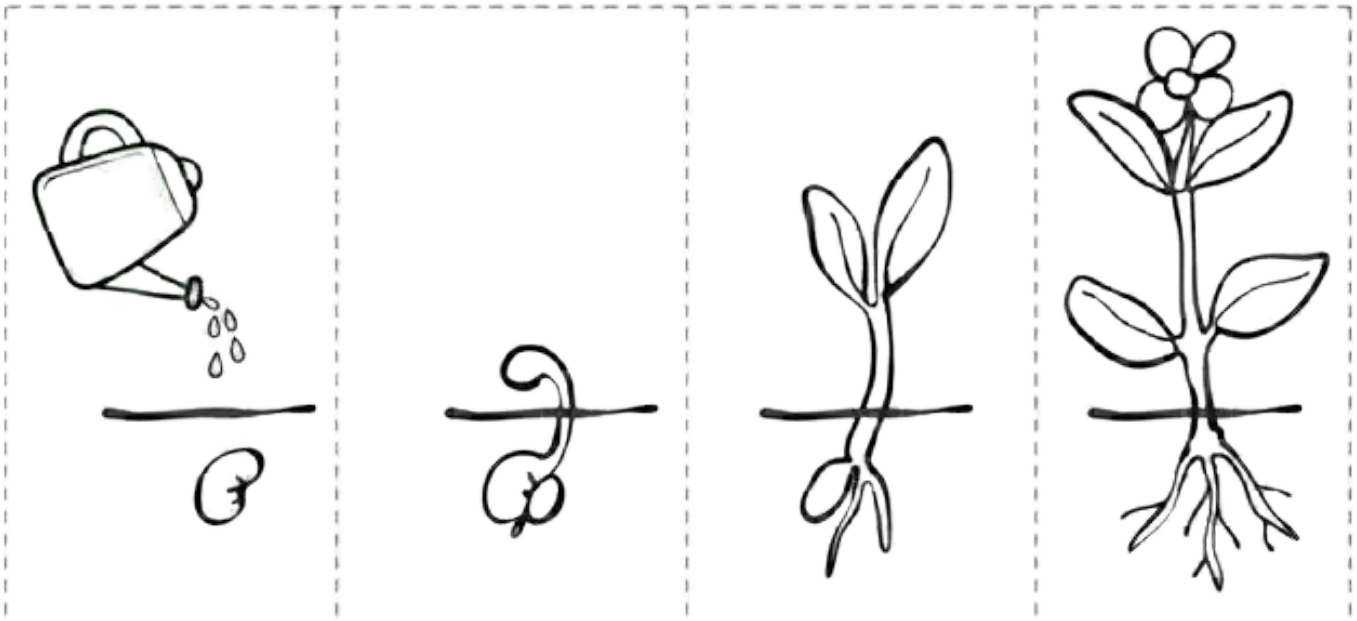

Aşağıdaki grafik çalışmasını yapar mısın?

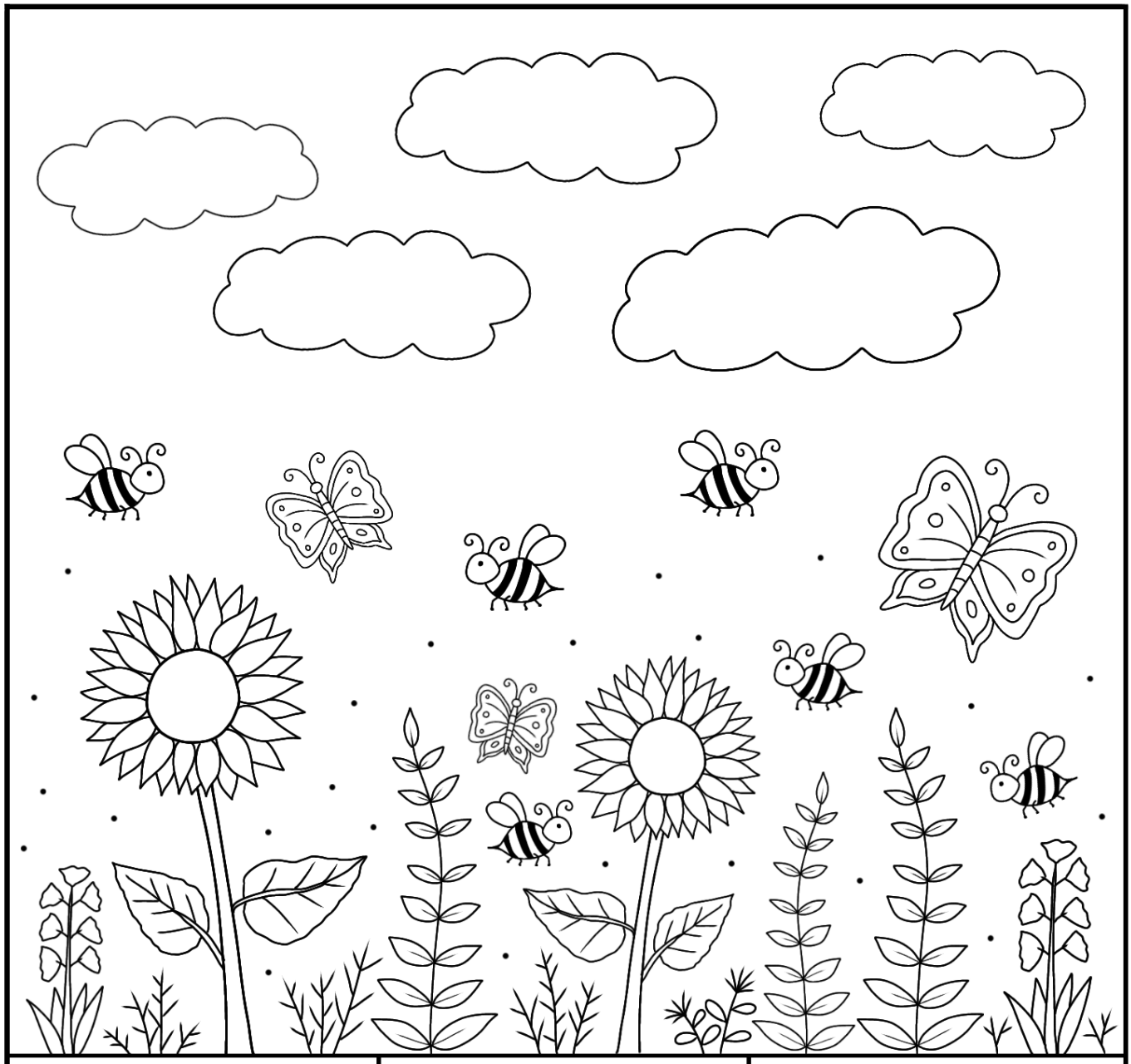

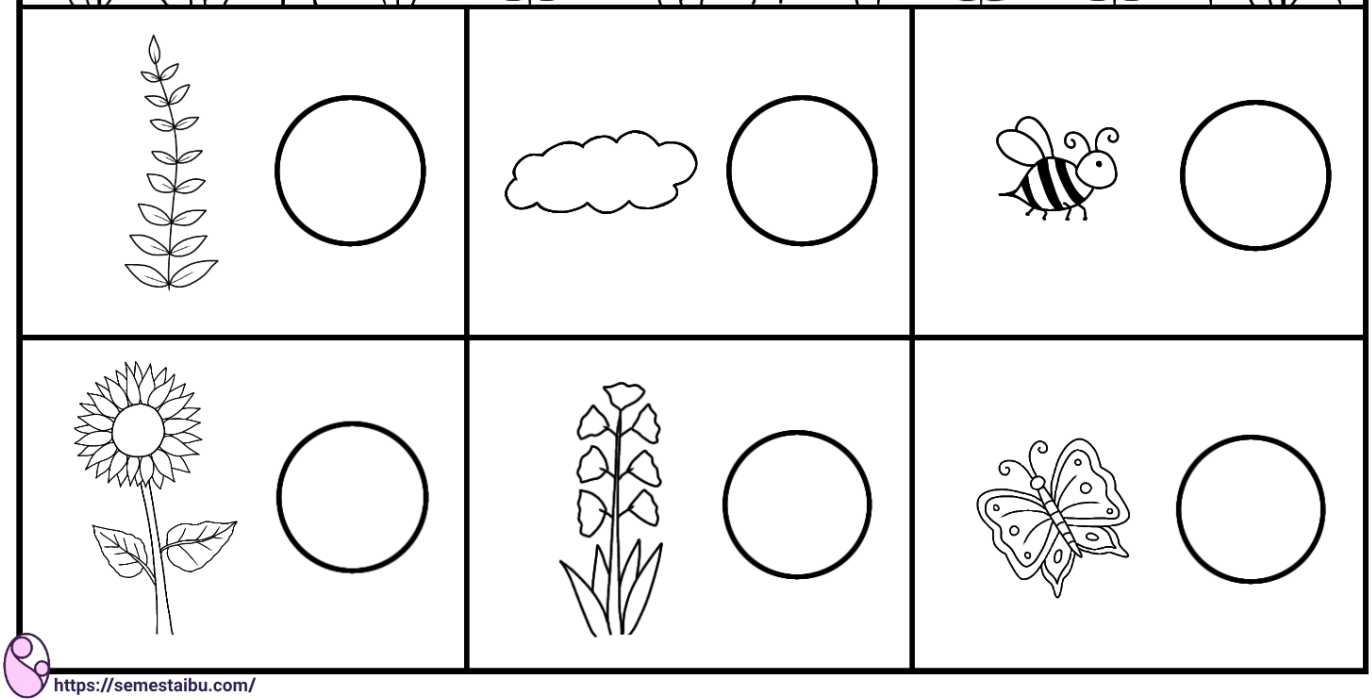

https://semestaibu.com/

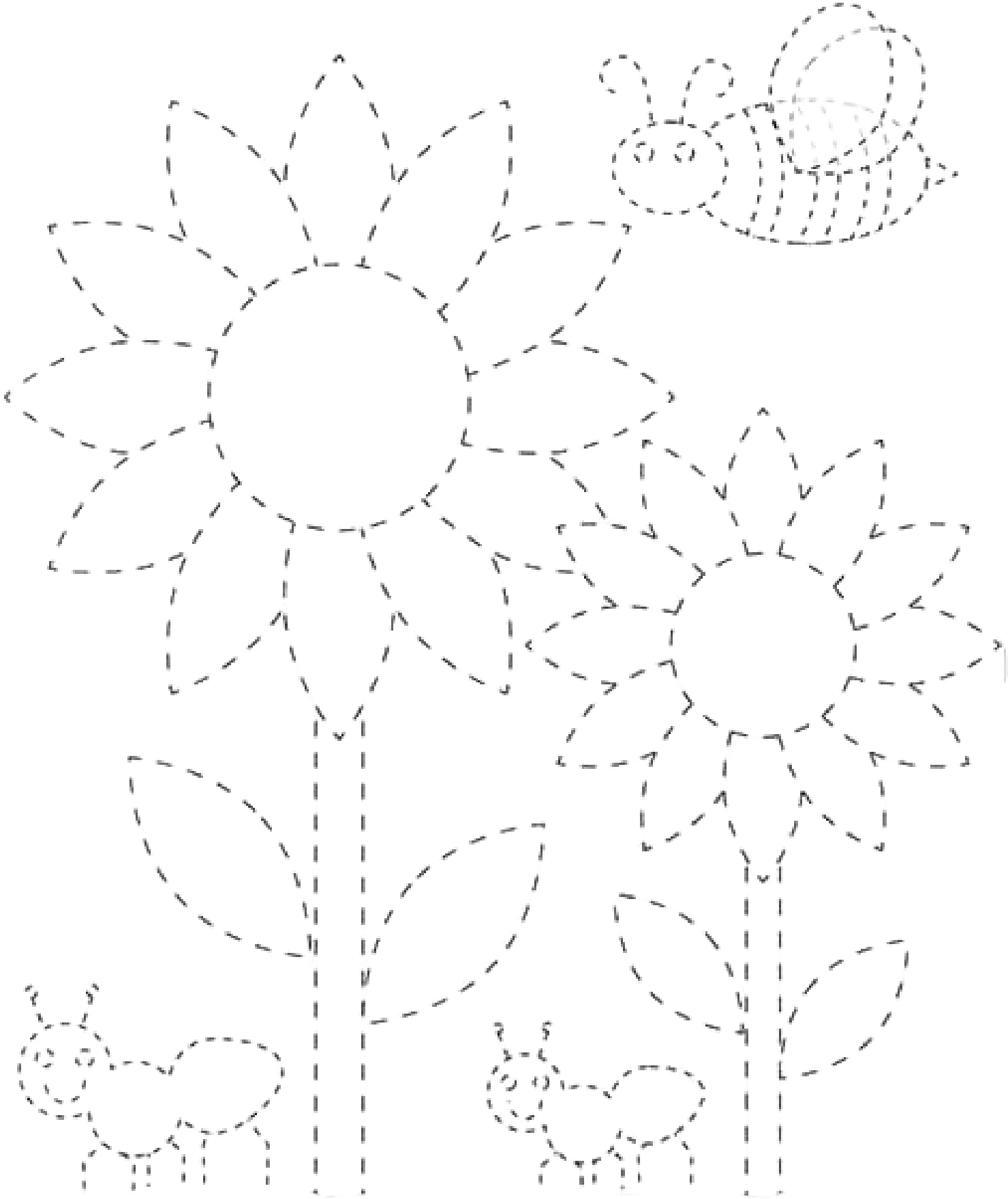

1 Sarı

2 Kahverengi

3 Yeşil

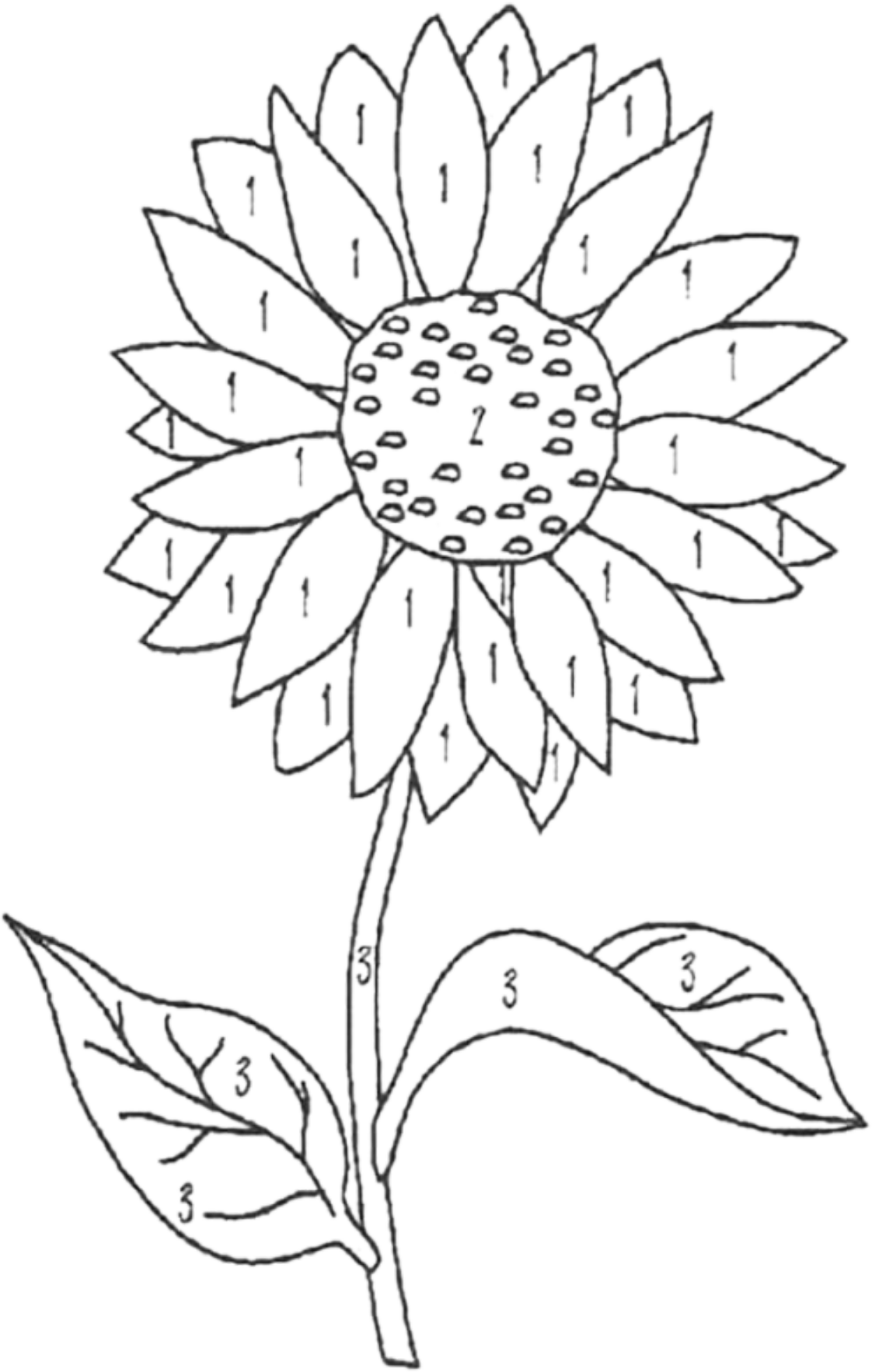

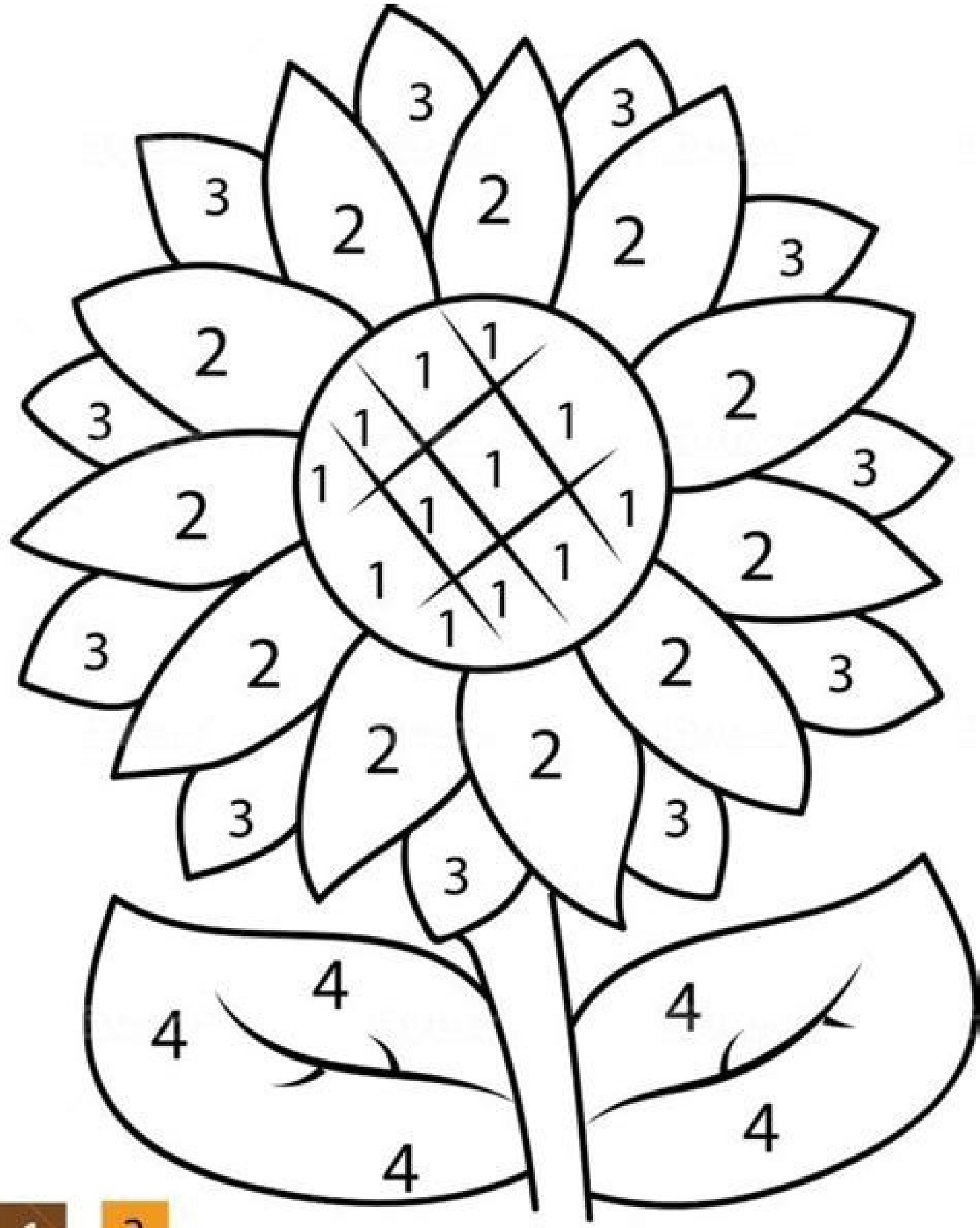

1	3
2	4

malvorlagen-seite.de

Nume:

Prenume:

Data :

http://catalinabirsan.com

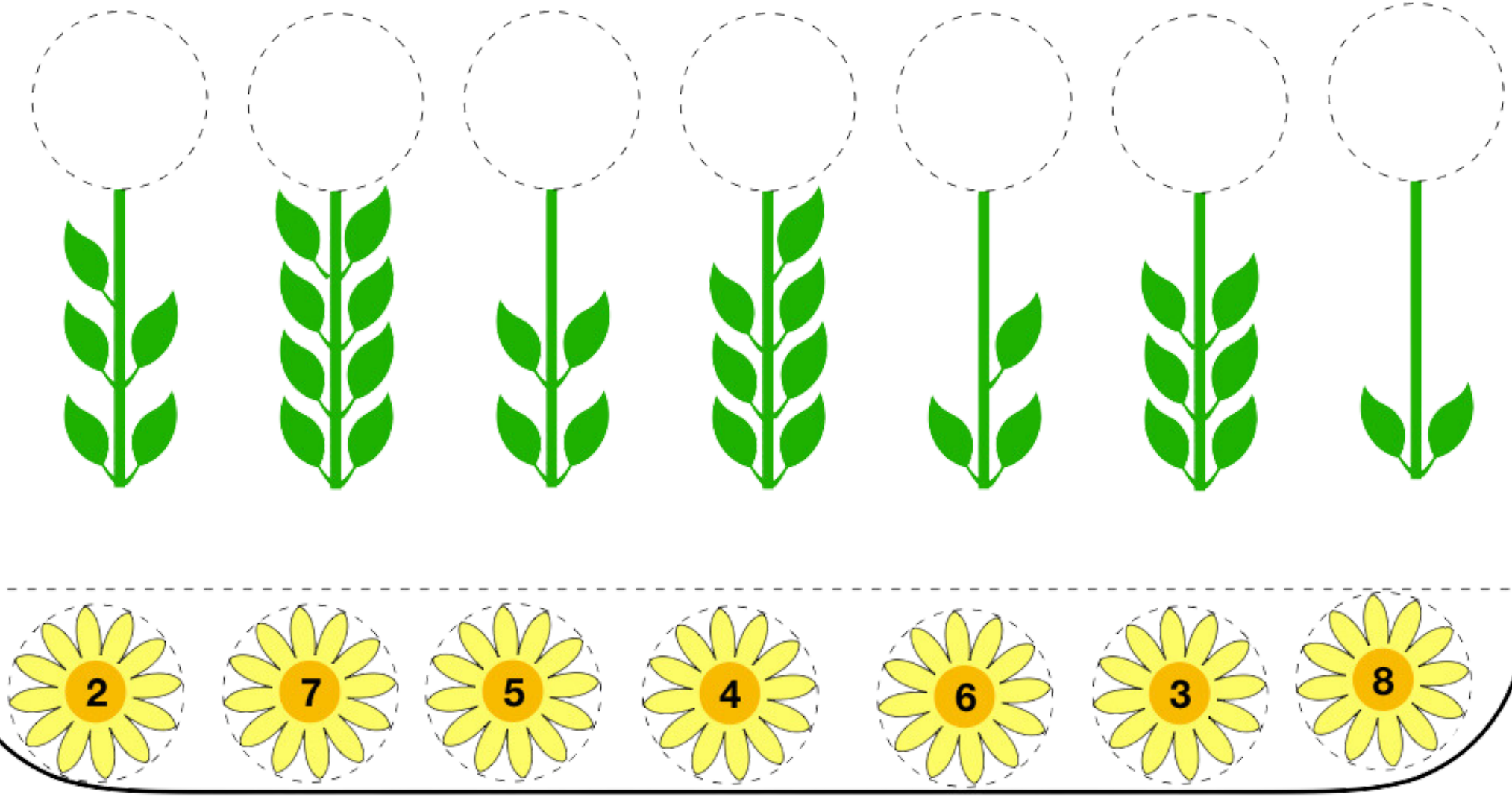

Aşağıdaki çiçeklerin üzerindeki sayıları inceleyelim ve sayı kadar gövdesinde yaprağı olan kısma keserek yapıştıralım.