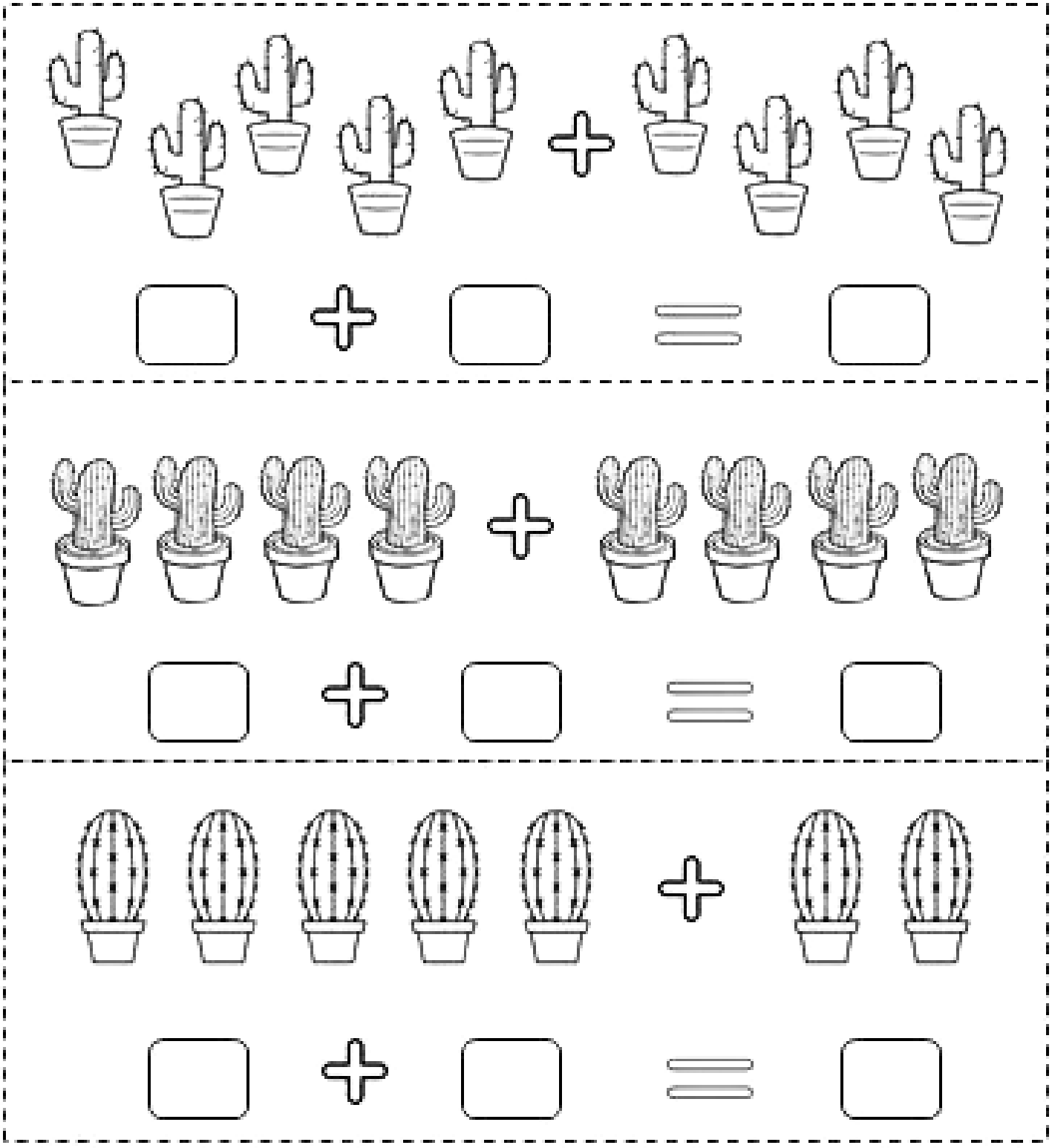

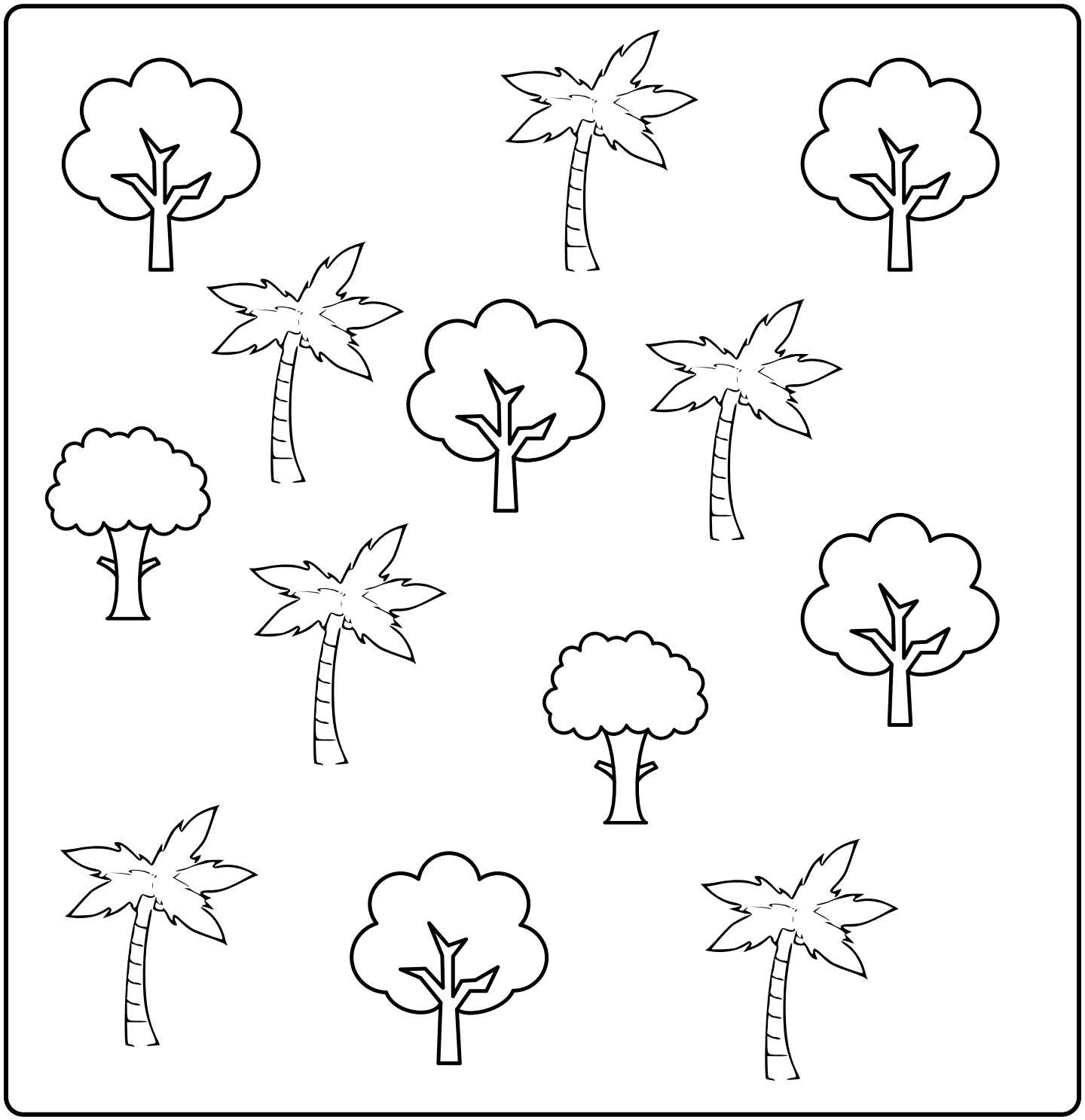

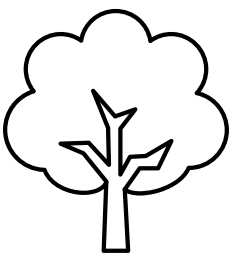

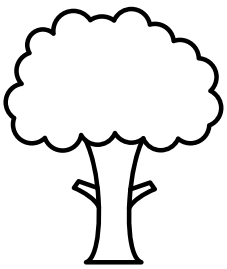

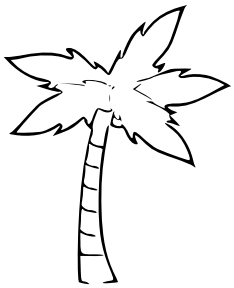

Aşağıdaki toplama işlemini yapar mısın?

annenin okulu

ÖRÜNTÜ ÇALIŞMASI

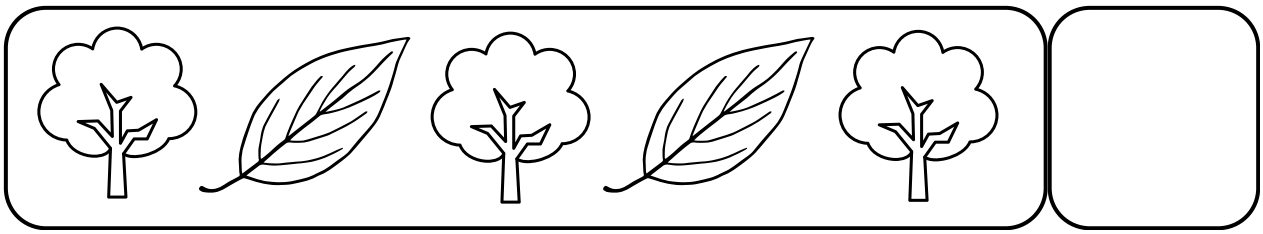

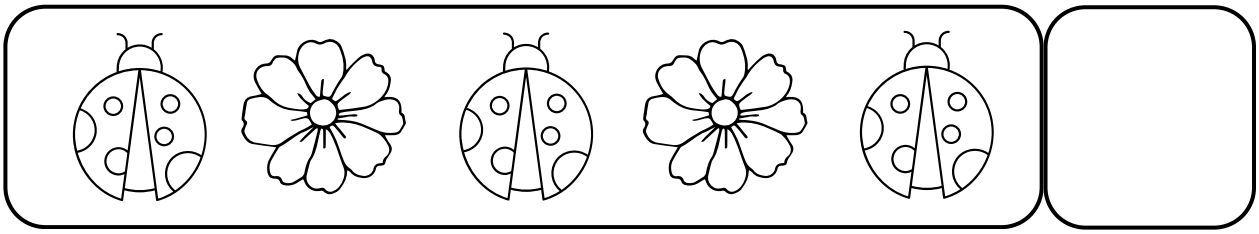

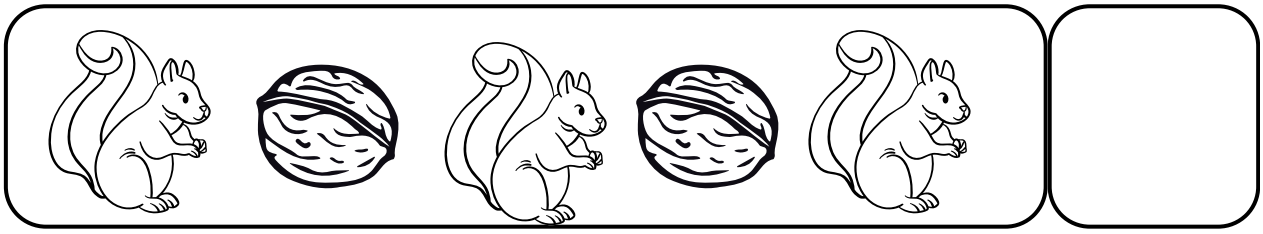

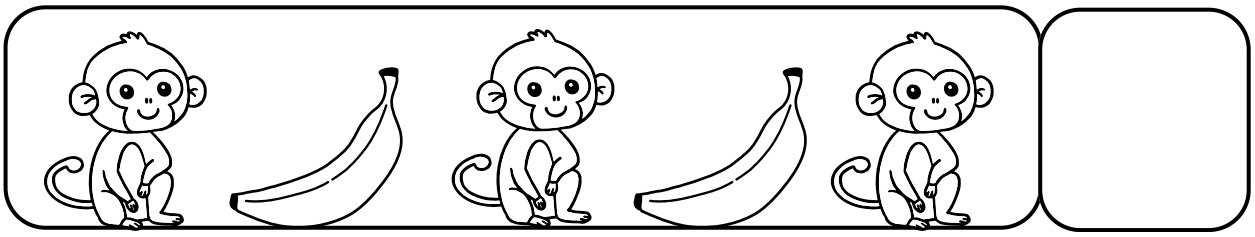

Aşağıdaki örüntü çalışmalarını tamamlar mısın?

annenin okulu

SİMETRİ ÇALIŞMASI

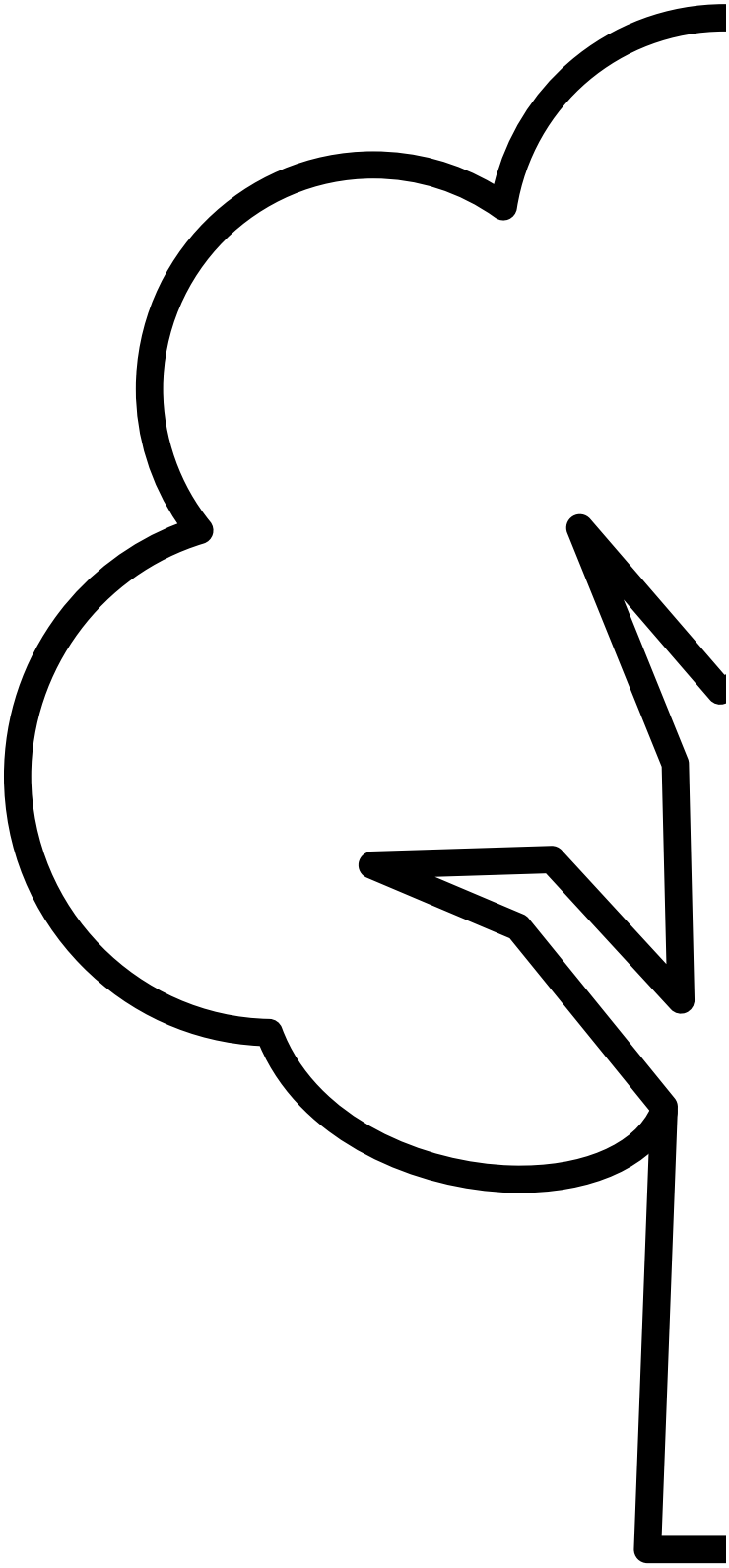

annenin okulu