Aşağıdaki sayıları tamamlar mısın?

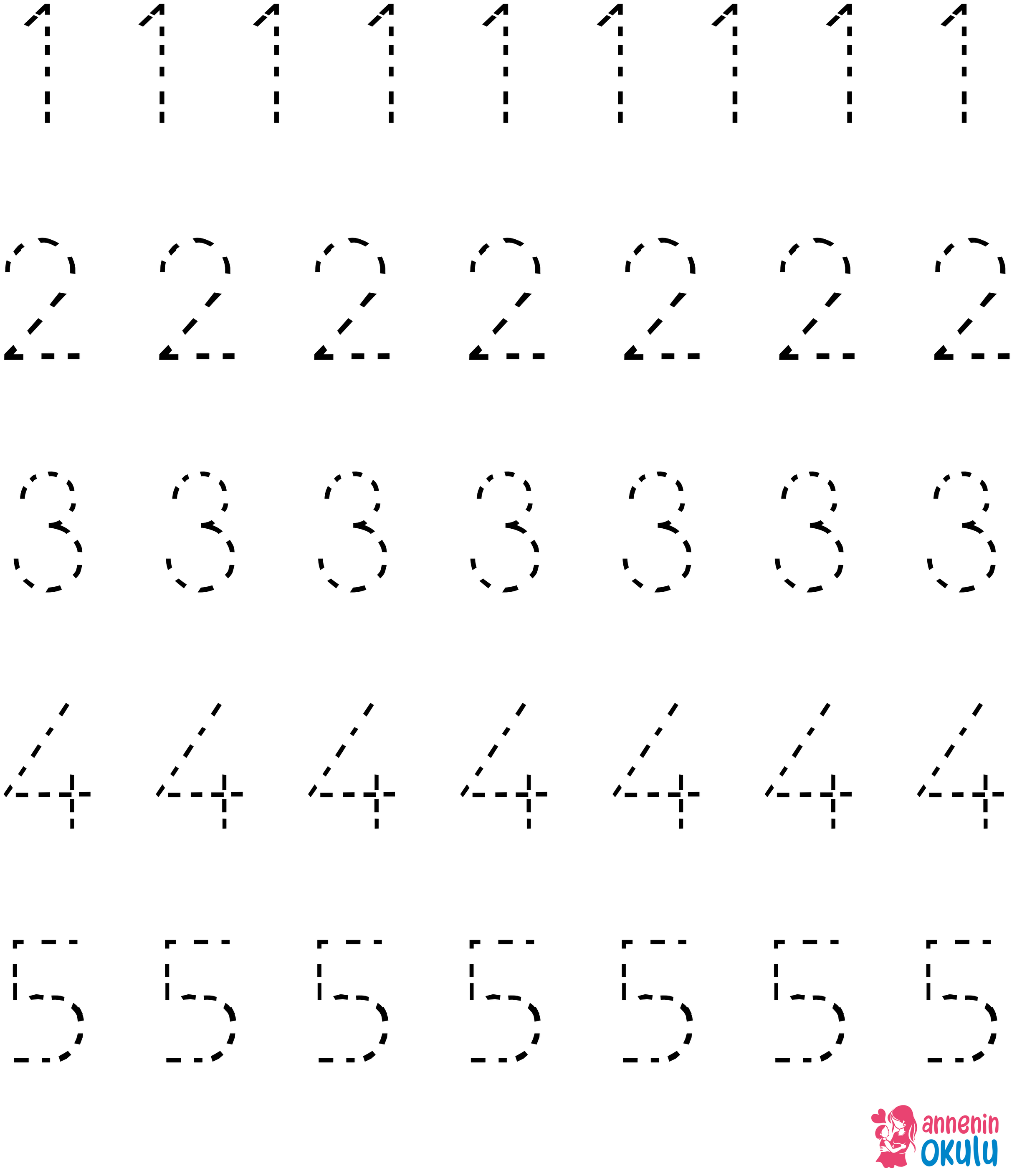

5 Sayılarını bulup örnekteki gibi daire içine alır mısın?

3 5

5

5

2

5 4

5

1 1

3

5 2 5

annenin okulu