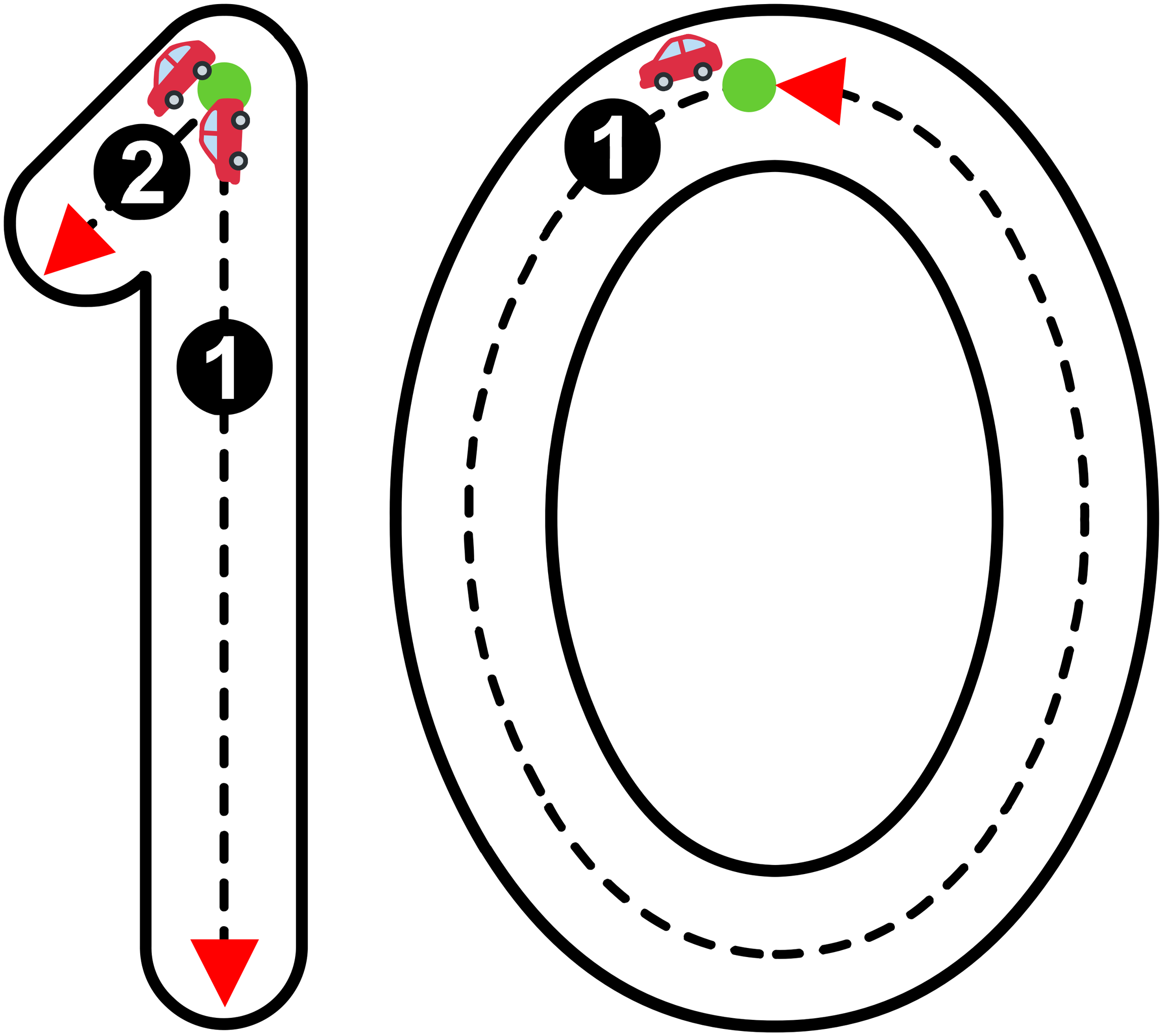

10 Rakamının içindeki arabaları ok işareti yönünde gidecekleri yere götürür müsün?

annenin okulu

10 RAKAMI BOYAMA

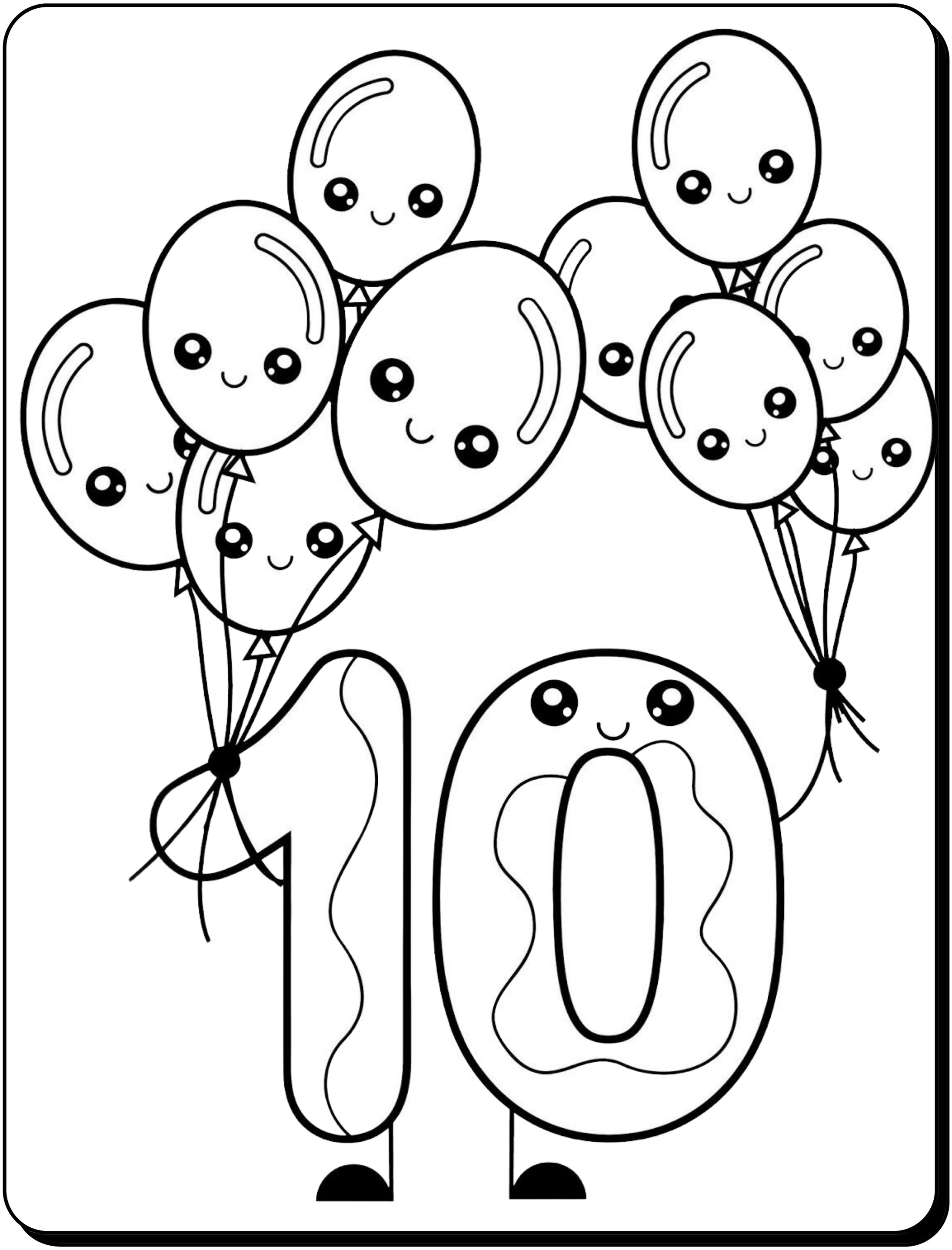

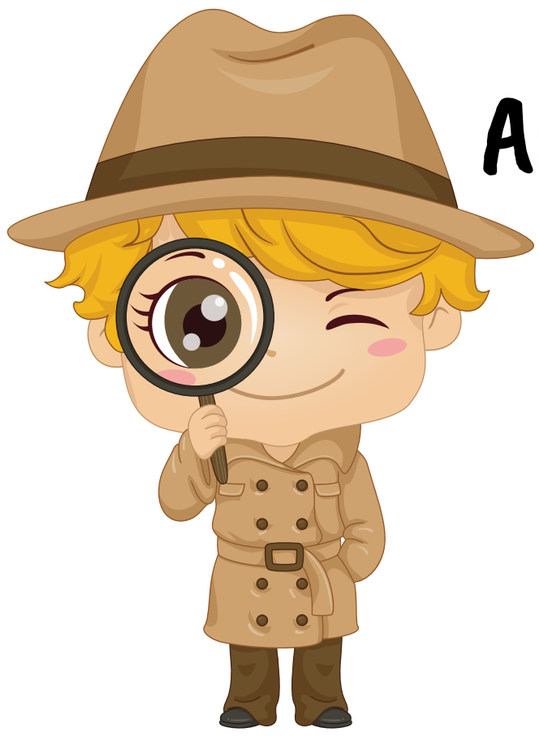

Aşağıdakilerden 10 yazan daireleri boyar mısın?

10

3 9 7 10 8

10 8 4 9 6

6 3 10 5 2

9 10 6 7 4

8 5 2 6 10

annenin okulu

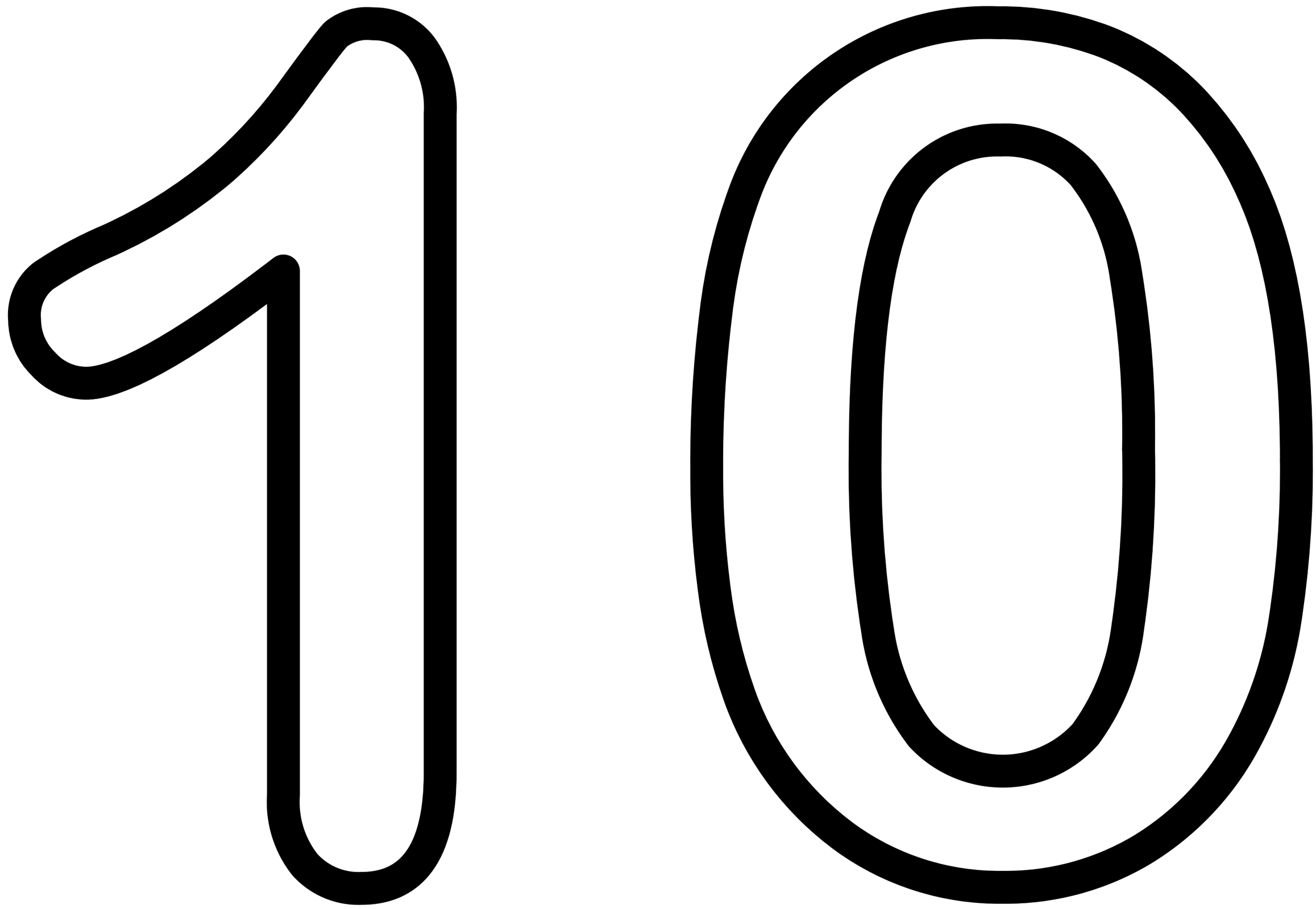

10 Rakamını kullanarak resim çizer misin?

annenin okulu

Aşağıda kaç tane maymun var?

Ahtopotları boyayıp 10 rakamlarının çizgilerinden giderek tamamlar mısın?

10

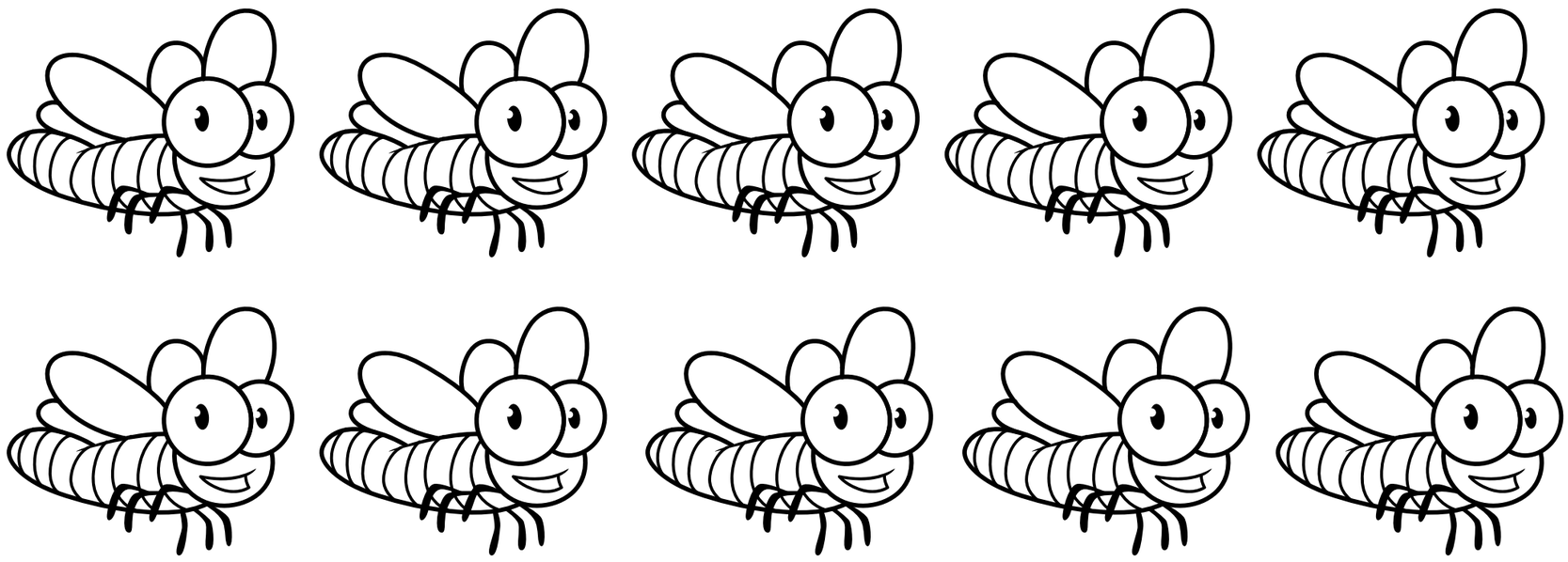

10 10 10 10 10 10

10 10 10 10 10 10

10 10 10 10 10 10

10 10 10 10 10 10

10 10 10 10 10 10

annenin okulu

1 1 1 1 1 1 1 1 1 1 1 1

2 2 2 2 2 2 2 2 2

3 3 3 3 3 3 3 3 3

4 4 4 4 4 4 4 4 4

5 5 5 5 5 5 5 5 5

6 6 6 6 6 6 6 6 6

7 7 7 7 7 7 7 7 7 7

8 8 8 8 8 8 8 8 8

9 9 9 9 9 9 9 9 9

10 10 10 10 10 10 10 10

annenin okulu

NUMBERS COLORING

www.bontontv.com

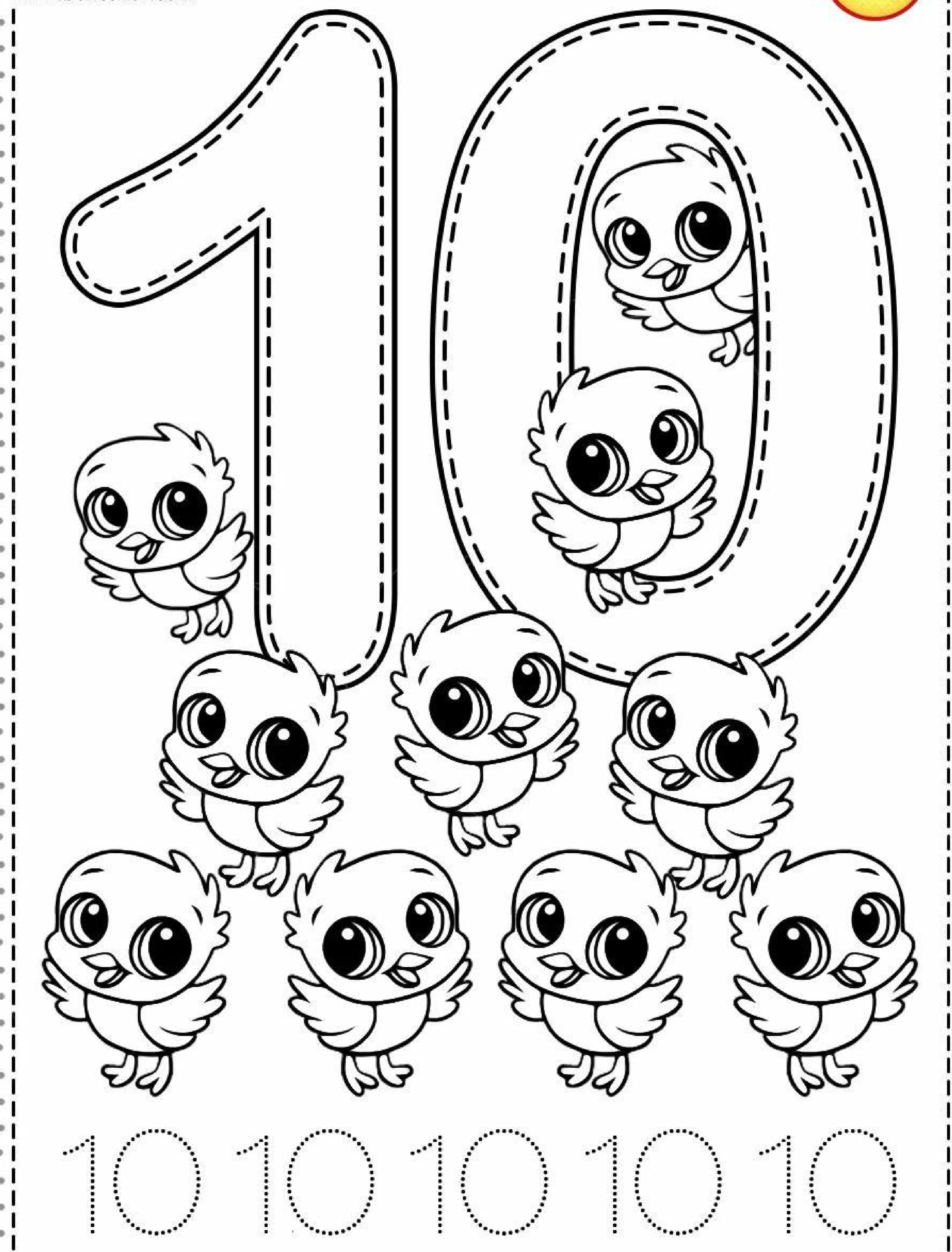

10 10 10 10 10

CASINHA DOS NÚMEROS

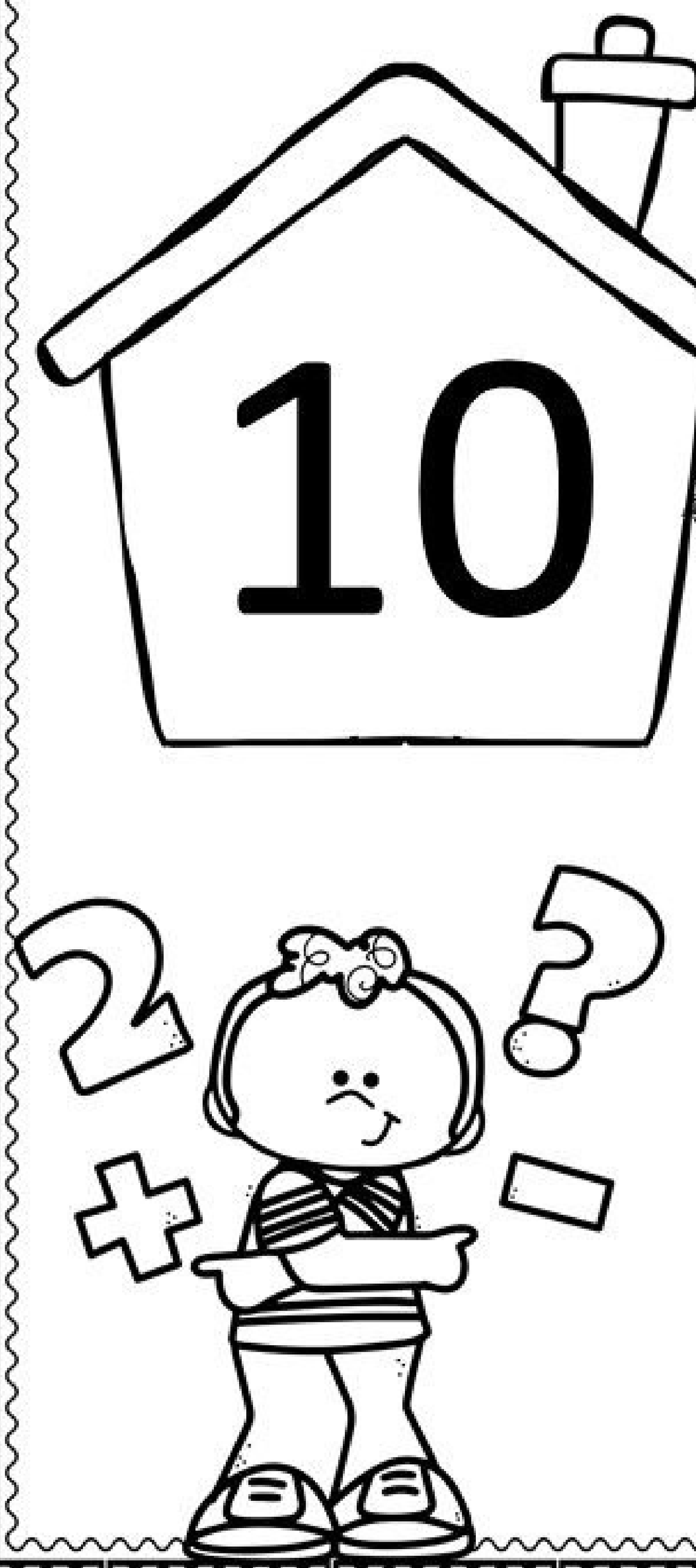

DESCUBRA O NÚMERO QUE SE FORMARÁ E EM SEGUIDA ESCREVA-O COMO NO EXEMPLO:

+1 = 11

+2 = _____

+3 = _____

+4 = _____

+5 = _____

+6 = _____

+7 = _____

+8 = _____

+9 = _____