Sayıların üzerinden geçerek tamamlar mısın?

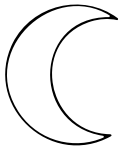	1 1 1 1 1 1
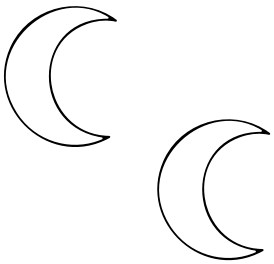	2 2 2 2 2
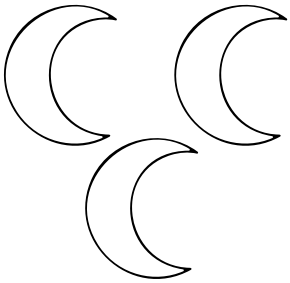	3 3 3 3 3
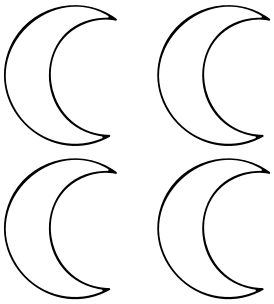	4 4 4 4 4
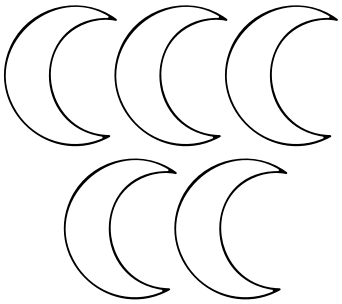	5 5 5 5 5

annenin okulu

Sayıların üzerinden geçerek tamamlar mısın?

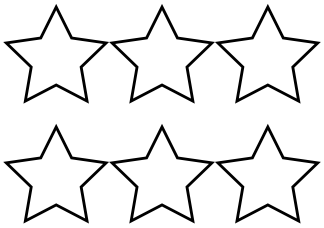	6 6 6 6 6
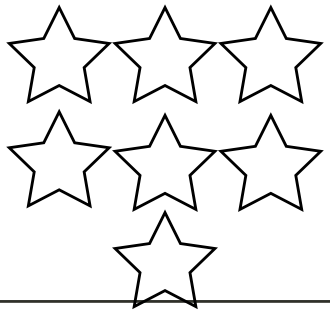	7 7 7 7 7
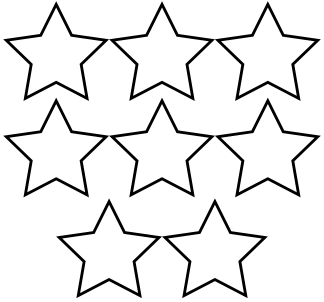	8 8 8 8 8
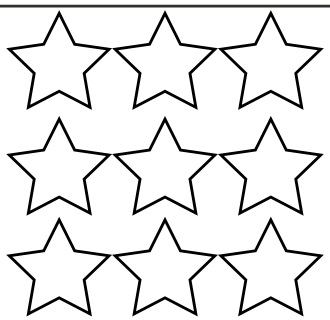	9 9 9 9 9
	0 0 0 0 0

annenin okulu

Aşağıdaki çizgi çalışmalarını yapar mısın?

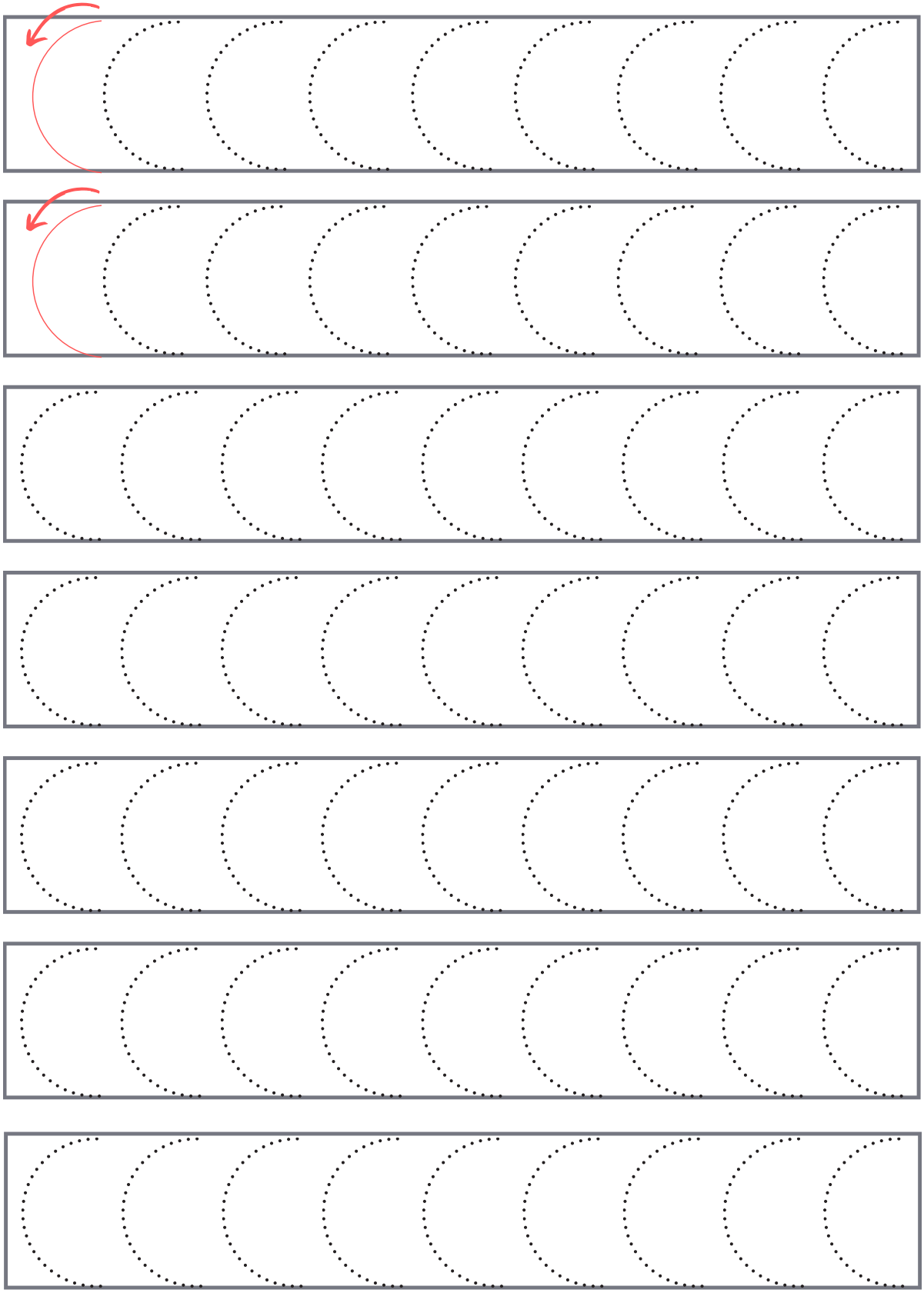

annenin okulu