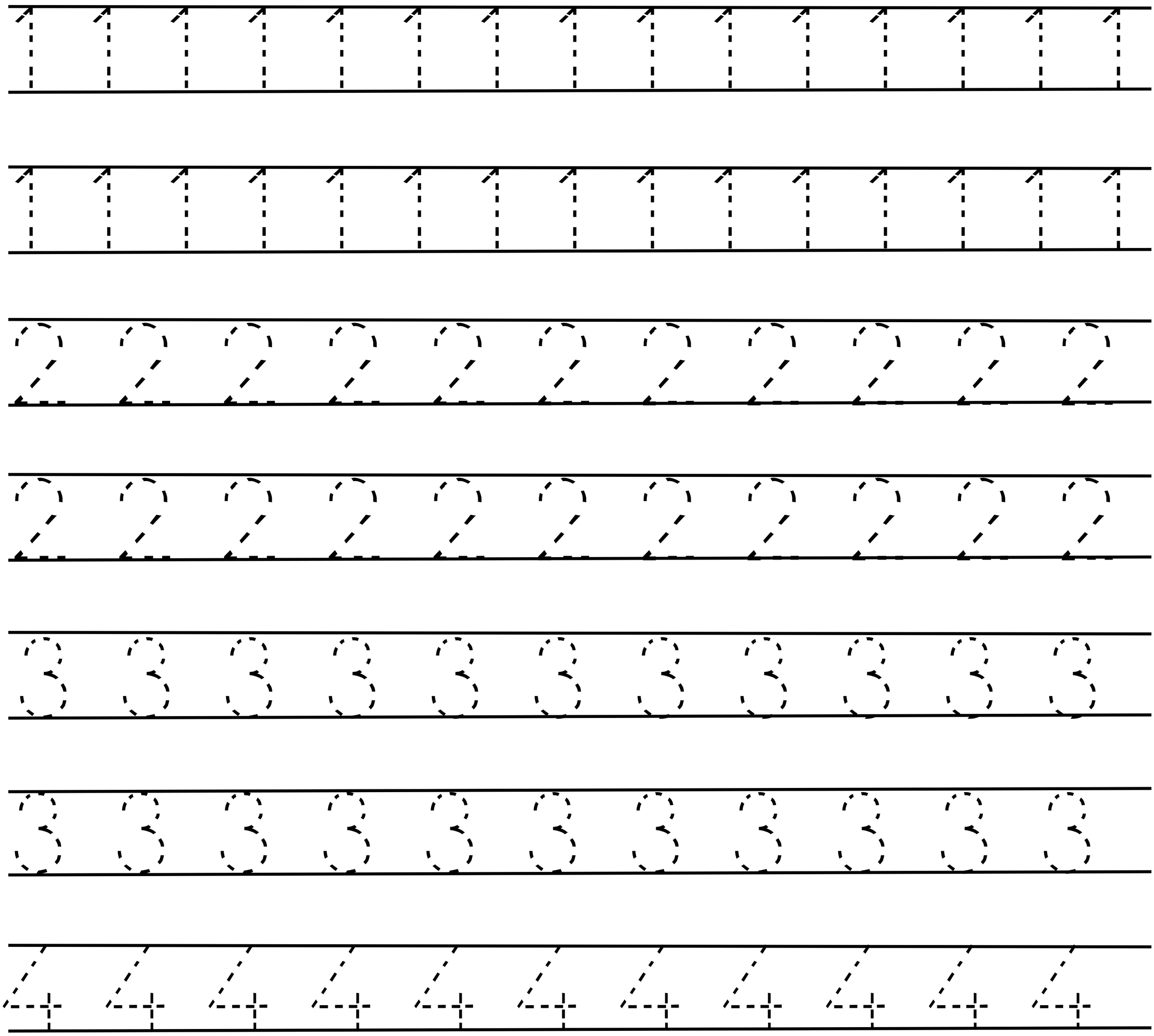
annenin okulu

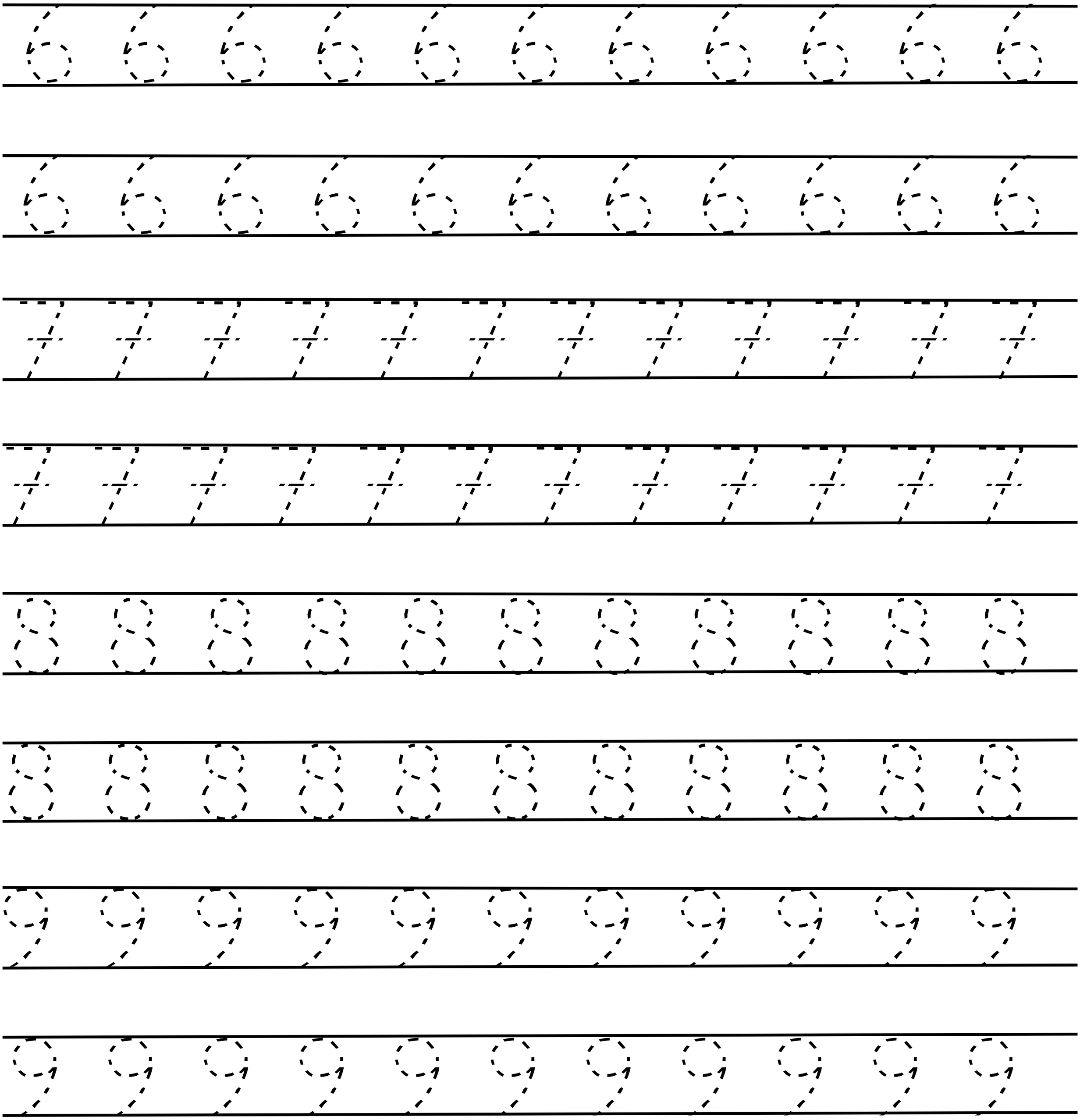
annenin
okulu

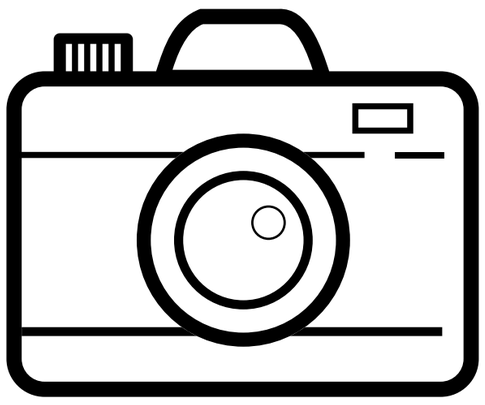

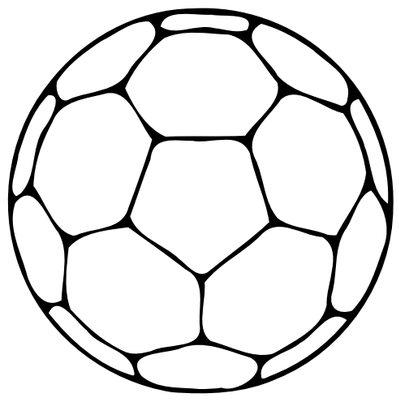

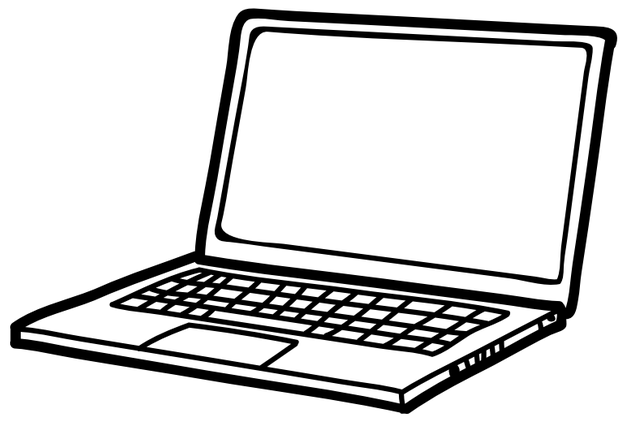

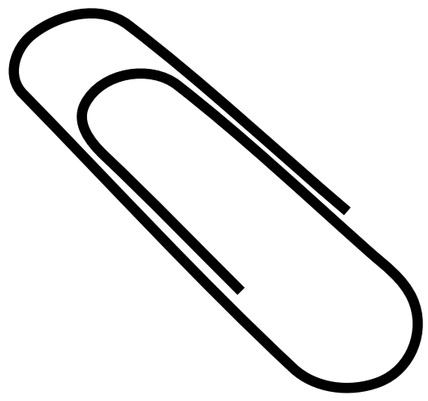

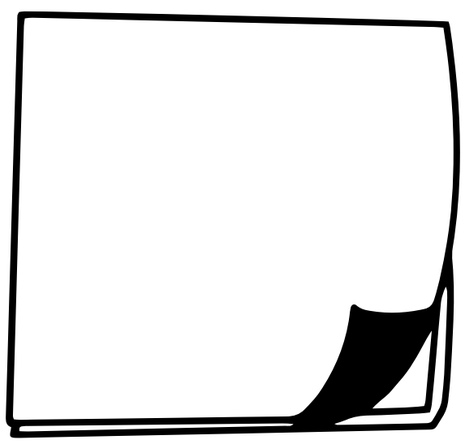

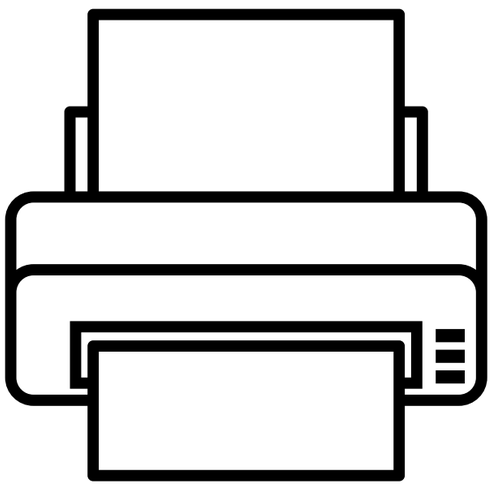

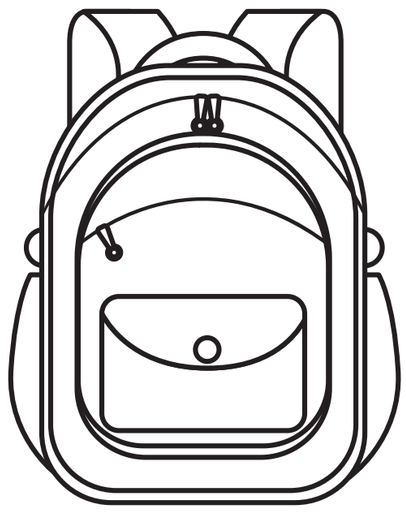

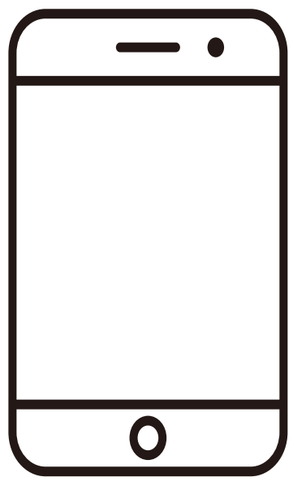

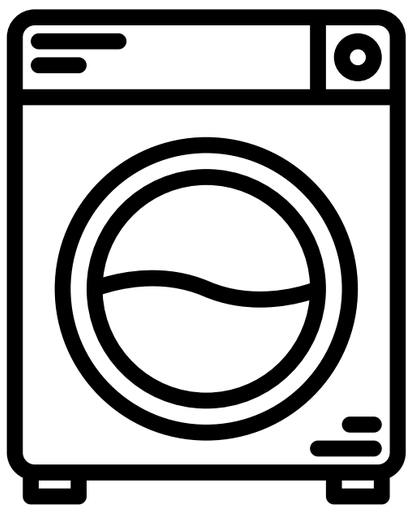

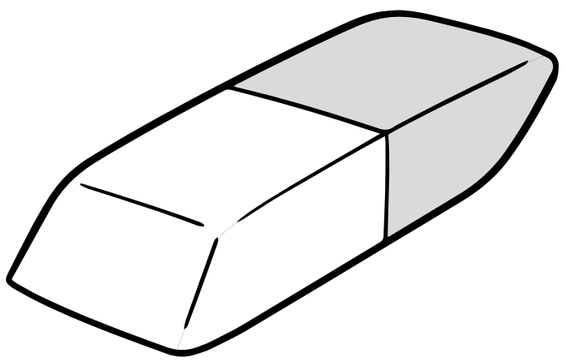

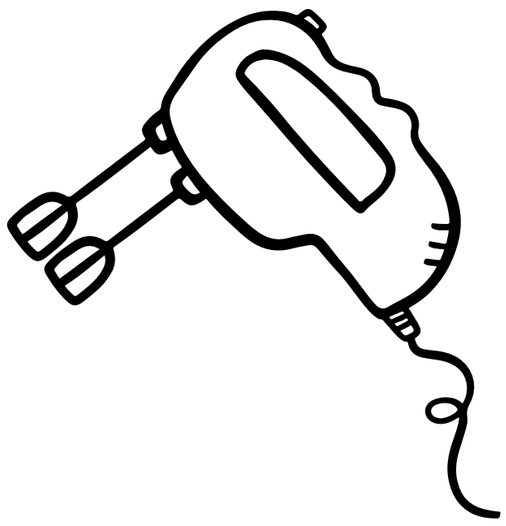

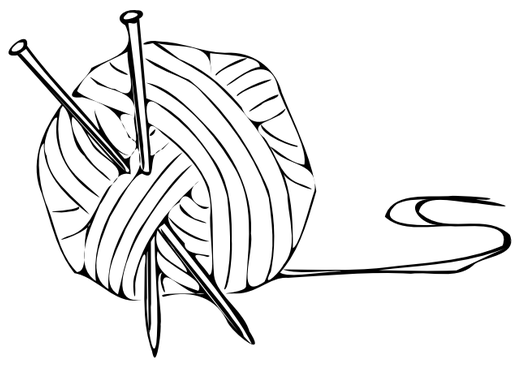

Aşağıdakilerden teknolojik aletlerin altındaki kutucuğu yeşil renge boyar mısın?

annenin okulu

Aşağıdakilerden hangisi dünyamızın ısı ve ışık kaynağıdır?bul ve boya.

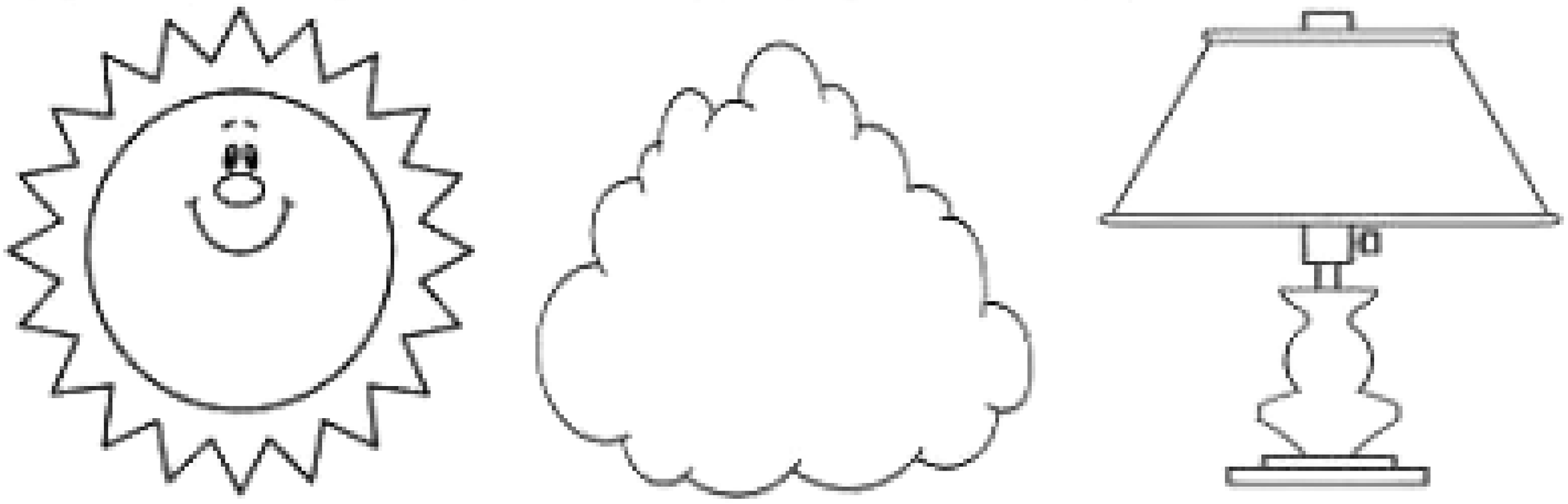

Aşağıdaki taşıtlardan hangisi ile uzaya gidilebilir bul ve boya.

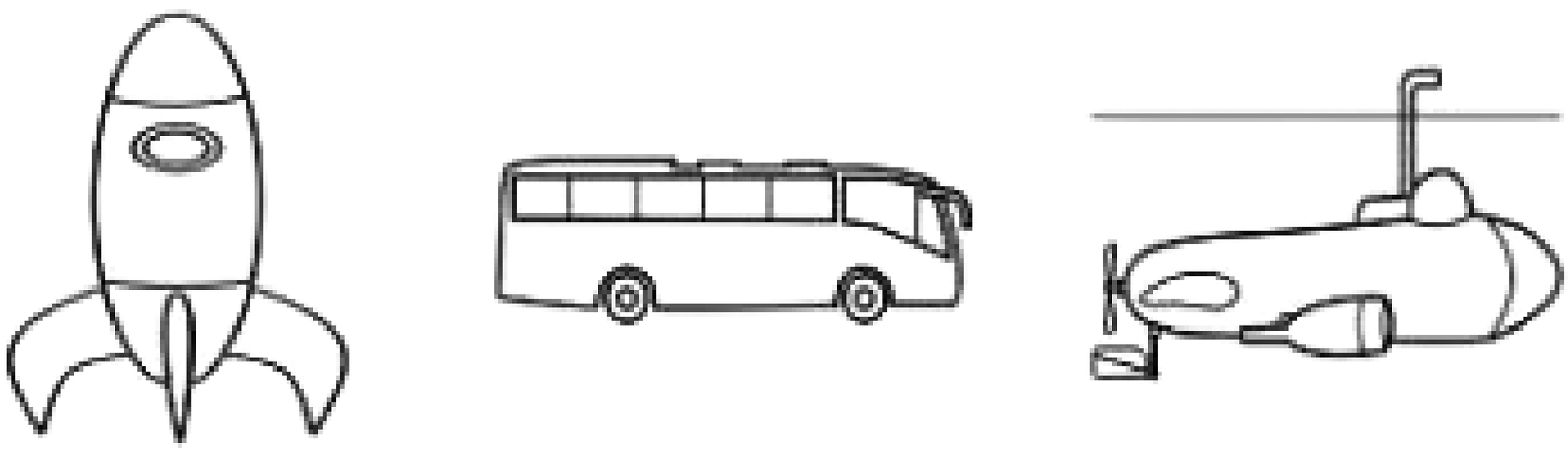

Aşağıdakilerden hangisi Astronot tur bul ve boya.

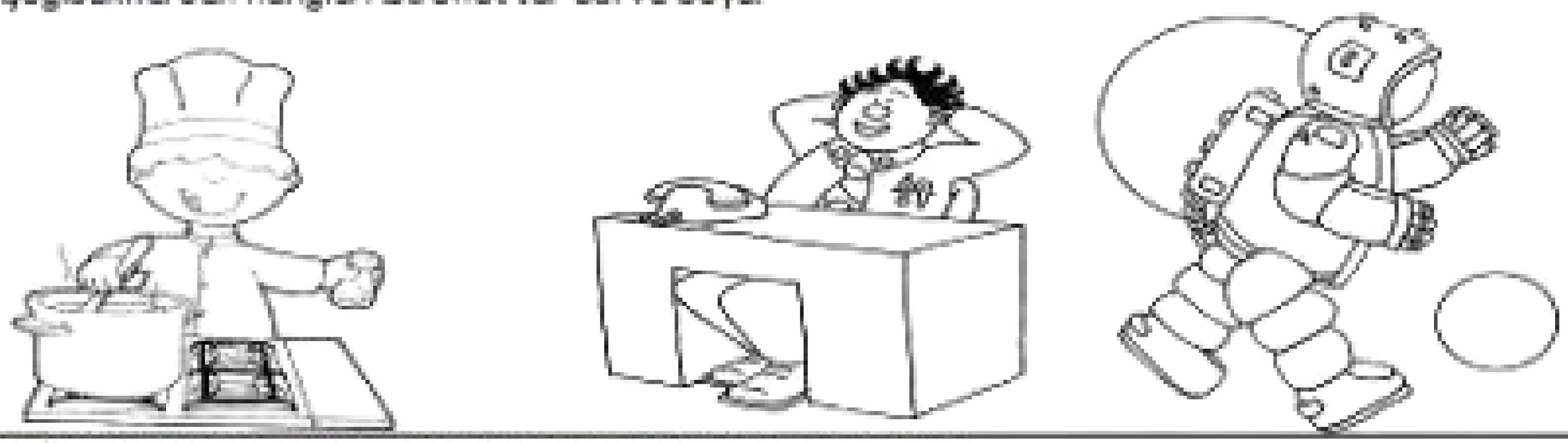

Aşağıdakilerden hangisini gökyüzünde göremeyiz bul ve boya.

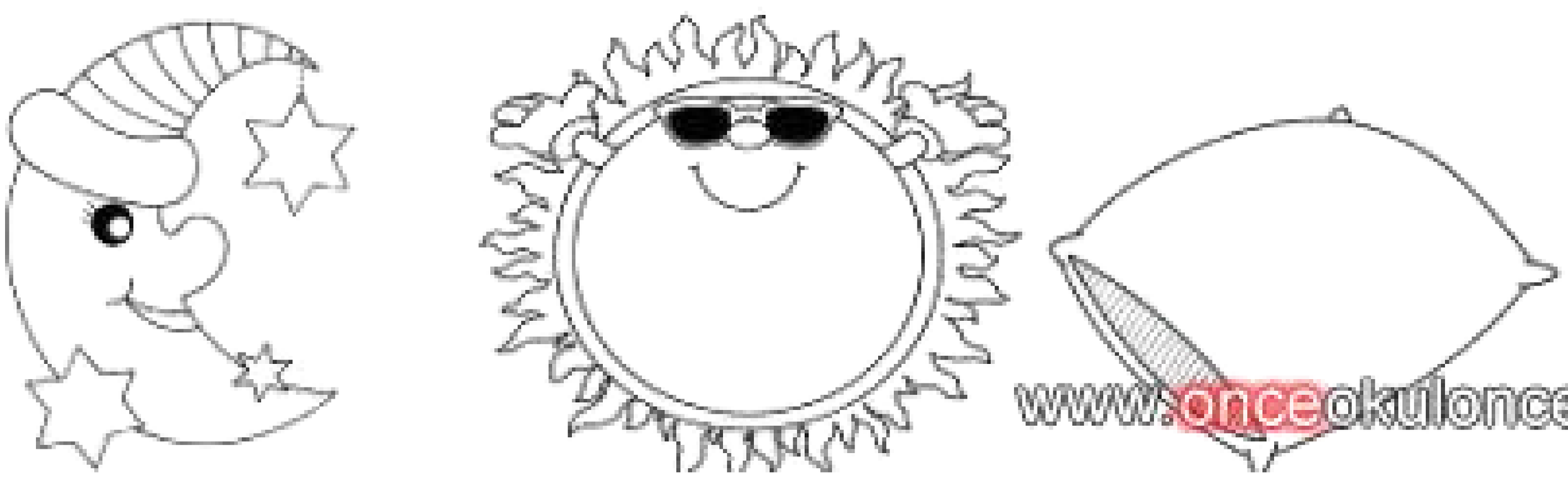

www.onceokuloncesi.com