


RAKAM ÇALIŞMASI




1	1	1	1
1	1	1	1
1	1	1	1
1	1	1	1
1	1	1	1


RAKAM ÇALIŞMASI



RAKAM ÇALIŞMASI



SAYILAR VE RENKLER



1



2



3



4




5



6




Aşağıdaki görselleri sayar mısın? Kaç tane var? Uygun sayıyı boyar mısın?




- ①
- ②
- ③




- ①
- ②
- ③




- ①
- ②
- ④



- ①
- ②
- ⑤



- ①
- ②
- ③



- ①
- ②
- ③